Download More Papers From GovtJobsAlert.In

Section : **General English**

Q.1 Select the most appropriate option to substitute the underlined segment in the given sentence. If there is no need to substitute it, select No Improvement.

The train pass over the long dark tunnel.

Ans
1. passes into
2. No Improvement
3. passed through
4. pass across

Question ID : **239087904**
Status : **Answered**
Chosen Option : **3**

Q.2 Find the part of the given sentence that has an error in it. If there is no error, choose 'No error'.

He did not have few hopes when he contested the election. /No error

Ans
1. few hopes when he
2. No error
3. He did not have
4. contested the election

Question ID : **239087901**
Status : **Answered**
Chosen Option : **1**

Q.3 Select the most appropriate option to fill in the blank.

I _____ blood in the hospital tomorrow.

Ans
1. will donate
2. had donated
3. have donated
4. was donating

Question ID : **239087906**
Status : **Answered**
Chosen Option : **1**

Comprehension:

In the following passage some words have been deleted. Fill in the blanks with the help of the alternatives given. Select the most appropriate option for each blank.

Download More Papers From GovtJobsAlert.In

Download More Papers From GovtJobsAlert.In

Education makes a person self-reliant. An (1)____ person is well equipped to take important decisions (2)____ life. He is the master of his (3)____ and fortune. On the other hand an illiterate person (4)____ help and guidance at every step. He feels helpless (5)____ is at the mercy of others.

SubQuestion No : 4

Q.4 Select the most appropriate option for blank No. 1.

Ans
- ✔ 1. educated
- ✘ 2. illiterate
- ✘ 3. wise
- ✘ 4. learned

Question ID : **239087908**
Status : **Answered**
Chosen Option : **3**

Comprehension:

In the following passage some words have been deleted. Fill in the blanks with the help of the alternatives given. Select the most appropriate option for each blank.

Education makes a person self-reliant. An (1)____ person is well equipped to take important decisions (2)____ life. He is the master of his (3)____ and fortune. On the other hand an illiterate person (4)____ help and guidance at every step. He feels helpless (5)____ is at the mercy of others.

SubQuestion No : 5

Q.5 Select the most appropriate option for blank No. 2.

Ans
- ✘ 1. on
- ✔ 2. in
- ✘ 3. at
- ✘ 4. to

Question ID : **239087909**
Status : **Answered**
Chosen Option : **2**

Comprehension:

In the following passage some words have been deleted. Fill in the blanks with the help of the alternatives given. Select the most appropriate option for each blank.

Education makes a person self-reliant. An (1)____ person is well equipped to take important decisions (2)____ life. He is the master of his (3)____ and fortune. On the other hand an illiterate person (4)____ help and guidance at every step. He feels helpless (5)____ is at the mercy of others.

SubQuestion No : 6

Q.6 Select the most appropriate option for blank No. 3.

Ans
- ✘ 1. lot
- ✘ 2. luck
- ✘ 3. chance
- ✔ 4. fate

Question ID : **239087910**
Status : **Answered**
Chosen Option : **4**

Comprehension:

Download More Papers From GovtJobsAlert.In

Download More Papers From GovtJobsAlert.In

In the following passage some words have been deleted. Fill in the blanks with the help of the alternatives given. Select the most appropriate option for each blank.

Education makes a person self-reliant. An (1)____ person is well equipped to take important decisions (2)____ life. He is the master of his (3)____ and fortune. On the other hand an illiterate person (4)____ help and guidance at every step. He feels helpless (5)____ is at the mercy of others.

SubQuestion No : 7

Q.7 Select the most appropriate option for blank No. 4.

Ans

✗ 1. has needed

✗ 2. is needing

✓ 3. needs

✗ 4. need

Question ID : **239087911**
Status : **Answered**
Chosen Option : **3**

Comprehension:

In the following passage some words have been deleted. Fill in the blanks with the help of the alternatives given. Select the most appropriate option for each blank.

Education makes a person self-reliant. An (1)____ person is well equipped to take important decisions (2)____ life. He is the master of his (3)____ and fortune. On the other hand an illiterate person (4)____ help and guidance at every step. He feels helpless (5)____ is at the mercy of others.

SubQuestion No : 8

Q.8 Select the most appropriate option for blank No. 5.

Ans

✗ 1. unless

✗ 2. but

✗ 3. though

✓ 4. and

Question ID : **239087912**
Status : **Answered**
Chosen Option : **3**

Q.9 Select the most appropriate antonym of the given word.

Current

Ans

✗ 1. Present

✗ 2. Modern

✗ 3. General

✓ 4. Past

Question ID : **239087916**
Status : **Answered**
Chosen Option : **4**

Q.10 Select the most appropriate option to substitute the underlined segment in the given sentence. If there is no need to substitute it, select No Improvement.

The housing problem in Mumbai <u>becomes</u> more serious day by day.

Ans

✗ 1. had become

Download More Papers From GovtJobsAlert.In

Download More Papers From GovtJobsAlert.In

✔ 2. is becoming

✘ 3. become

✘ 4. No Improvement

Question ID : **239087902**
Status : **Answered**
Chosen Option : **2**

Q.11 Select the most appropriate synonym of the given word.

Courteous

Ans

✔ 1. Polite

✘ 2. Arrogant

✘ 3. Optional

✘ 4. Meritorious

Question ID : **239087913**
Status : **Answered**
Chosen Option : **1**

Q.12 Select the most appropriate option to fill in the blank.

Young people from disadvantaged homes look for ____ in government jobs.

Ans

✘ 1. capability

✘ 2. ability

✘ 3. utility

✔ 4. stability

Question ID : **239087924**
Status : **Answered**
Chosen Option : **3**

Q.13 Select the most appropriate antonym of the given word.

Familiar

Ans

✘ 1. Usual

✘ 2. Common

✘ 3. Known

✔ 4. Strange

Question ID : **239087915**
Status : **Answered**
Chosen Option : **4**

Q.14 Select the most appropriate option to fill in the blank.

My mother is the ____ inspiration in my life.

Ans

✘ 1. most biggest

✘ 2. bigger

✘ 3. big

✔ 4. biggest

Download More Papers From GovtJobsAlert.In

Download More Papers From GovtJobsAlert.In

Question ID : **239087905**
Status : **Answered**
Chosen Option : **3**

Q.15 Select the most appropriate meaning of the given idiom.

To feel at home

Ans
1. To be rarely at home
2. To feel comfortable
3. To miss one's home
4. To feel out of place

Question ID : **239087918**
Status : **Answered**
Chosen Option : **2**

Q.16 Select the most appropriate option to fill in the blank.

I am always ____ for good books.

Ans
1. looking into
2. looking down
3. looking out
4. looking after

Question ID : **239087923**
Status : **Answered**
Chosen Option : **3**

Q.17 Select the most appropriate option to substitute the underlined segment in the given sentence. If there is no need to substitute it, select No Improvement.

Not only the parents <u>but also</u> the children were sad at leaving the house.

Ans
1. and also
2. so even
3. as also
4. No Improvement

Question ID : **239087903**
Status : **Answered**
Chosen Option : **4**

Q.18 Select the most appropriate synonym of the given word.

Infuriate

Ans
1. Enhance
2. Endow
3. Engage
4. Enrage

Question ID : **239087914**
Status : **Not Answered**
Chosen Option : **--**

Download More Papers From GovtJobsAlert.In

Download More Papers From GovtJobsAlert.In

Q.19 **Find the part of the given sentence that has an error in it. If there is no error, choose 'No error'.**

It is easier to preach then to follow. /No error

Ans
- ✗ 1. It is easier
- ✗ 2. No error
- ✓ 3. then to follow
- ✗ 4. to preach

Question ID : **239087900**
Status : **Answered**
Chosen Option : **1**

Q.20 **Choose the correctly spelt word.**

Ans
- ✗ 1. Eddition
- ✗ 2. Enfluence
- ✗ 3. Forrward
- ✓ 4. Foreign

Question ID : **239087922**
Status : **Answered**
Chosen Option : **4**

Q.21 **Choose the correctly spelt word.**

Ans
- ✗ 1. Extravagent
- ✗ 2. Extrevagant
- ✓ 3. Extravagant
- ✗ 4. Extrawagant

Question ID : **239087921**
Status : **Answered**
Chosen Option : **3**

Q.22 **Select the most appropriate meaning of the given idiom.**

Go getter

Ans
- ✓ 1. A real achiever
- ✗ 2. One who runs away
- ✗ 3. One who does the right thing
- ✗ 4. A greedy person

Question ID : **239087917**
Status : **Answered**
Chosen Option : **1**

Q.23 **Find the part of the given sentence that has an error in it. If there is no error, choose 'No error'.**

Sterling is only twenty four but have achieved so much in his professional football career.

Ans
- ✗ 1. in his professional football career

Download More Papers From GovtJobsAlert.In

Download More Papers From GovtJobsAlert.In

✗ 2. Sterling is only twenty four

✓ 3. but have achieved so much

✗ 4. No error

Question ID : **239087899**
Status : **Answered**
Chosen Option : **3**

Q.24 Choose the most appropriate word that can substitute the given group of words.

The art of creating and arranging dances

Ans

✗ 1. Calligraphy

✗ 2. Geology

✗ 3. Seismology

✓ 4. Choreography

Question ID : **239087920**
Status : **Answered**
Chosen Option : **4**

Q.25 Choose the most appropriate word that can substitute the given group of words.

A violent windstorm

Ans

✗ 1. Draught

✗ 2. Drought

✓ 3. Tempest

✗ 4. Temperate

Question ID : **239087919**
Status : **Answered**
Chosen Option : **1**

Section : **General Intelligence & Reasoning**

Q.1 Read the given statements and conclusions carefully. Assuming that the information given in the statements is true, even if it appears to be at variance with commonly known facts, decide which of the given conclusions logically follow(s) from the statements.

Statements:
I. All P are Q.
II. Some Q are Z.
III. Some Z are T.

Conclusions:
I. Some T are P.
II. Some P are Z.
III. No T is Z.

Ans

✓ 1. None of the conclusions follow.

✗ 2. Only conclusion II follows.

✗ 3. Only conclusion I follows.

✗ 4. Both conclusions II and III follow.

Question ID : **239087660**
Status : **Answered**
Chosen Option : **1**

Download More Papers From GovtJobsAlert.In

Download More Papers From GovtJobsAlert.In

Q.2

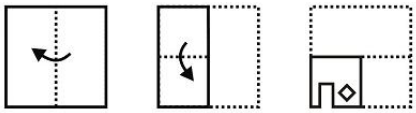

The sequence of folding a piece of paper and the manner in which the folded paper has been cut is shown in the following figures. How would this paper look when unfolded?

Ans

✗ 1.

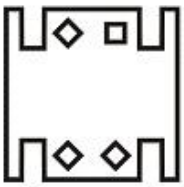

✗ 2.

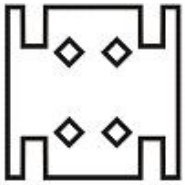

✗ 3.

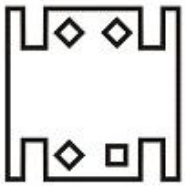

✓ 4.

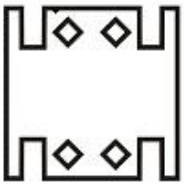

Question ID : **239087672**
Status : **Answered**
Chosen Option : **4**

Q.3 Identify the diagram that best represents the relationship between the given classes.

Lawyer, Engineer, Doctor

Ans

✗ 1.

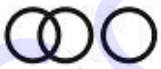

✓ 2.

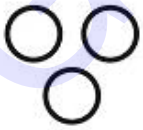

✗ 3.

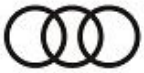

✗ 4.

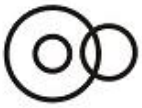

Question ID : **239087673**
Status : **Answered**

Download More Papers From GovtJobsAlert.In

Download More Papers From GovtJobsAlert.In

Chosen Option : **2**

Q.4 **Six cars labelled D, F, H, J, L and N are parked around a circular path facing towards the centre (not necessarily in the same order). H is third to the right of N. J is to the immediate left of D. F is second to the left of N. D is second to the left of F. Which car is parked second to the right of H?**

Ans

✗ 1. F

✗ 2. N

✗ 3. J

✓ 4. L

Question ID : **239087657**
Status : **Answered**
Chosen Option : **3**

Q.5 **In a certain code language, 'PLANTS' is written as 'QNBPUU'. What will be the code for 'KIDNEY' in that code language?**

Ans

✗ 1. LKFPFA

✗ 2. MLEQGE

✓ 3. LKEPFA

✗ 4. MLFQGB

Question ID : **239087654**
Status : **Answered**
Chosen Option : **3**

Q.6 **Select the option that is related to the third term in the same way as the second term is related to the first term.**

Eraser : Pencil :: Chair : ?

Ans

✗ 1. Plastic

✗ 2. Wood

✓ 3. Table

✗ 4. Sit

Question ID : **239087651**
Status : **Answered**
Chosen Option : **3**

Q.7 **In a certain code language, 'RIP' is written as '42' and 'MOL' is written as '39'. What will be the code for 'GAN' in that code language?**

Ans

✗ 1. 22

✗ 2. 20

✓ 3. 21

✗ 4. 23

Question ID : **239087656**
Status : **Answered**
Chosen Option : **3**

Q.8 **If the given two numbers are interchanged, which of the following equations will become correct?**

Download More Papers From GovtJobsAlert.In

Download More Papers From GovtJobsAlert.In

3 and 5

Ans
1. 3 + 5 − 4 × 2 = −1
2. 1 + 9 ÷ 3 + 5 = 9
3. 6 + 5 × 2 − 3 = 7
4. 3 + 4 − 1 × 5 = 2

Question ID : **239087666**
Status : **Answered**
Chosen Option : **3**

Q.9 **Six actors, C, E, G, I, K and M, are sitting around a circular table facing towards the centre (not necessarily in the same order). M is second to the left of G. E is second to the right of C. K is to the immediate left of M. Who is sitting to the immediate right of E?**

Ans
1. I
2. M
3. K
4. G

Question ID : **239087658**
Status : **Answered**
Chosen Option : **1**

Q.10 **In a certain code language, 'POLE' is written as '48' and 'ROG' is written as '40'. What will be the code for 'TIP' in that code language?**

Ans
1. 35
2. 45
3. 48
4. 44

Question ID : **239087655**
Status : **Answered**
Chosen Option : **2**

Q.11 **Select the option in which the letters share the same relationship as that shared by the given pair of letters.**

GOM : JSR :: ?

Ans
1. COB : FSG
2. MOP : PSV
3. RAT : UFY
4. LAP : OFU

Question ID : **239087652**
Status : **Answered**
Chosen Option : **1**

Q.12

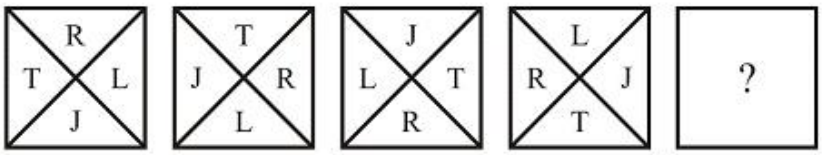

Download More Papers From GovtJobsAlert.In

Download More Papers From GovtJobsAlert.In

Select the figure that will come next in the following series.

Ans

✗ 1.
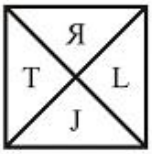

✗ 2.
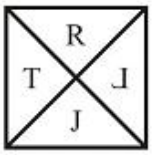

✓ 3.
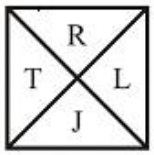

✗ 4.
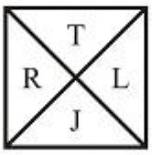

Question ID : **239087668**
Status : **Answered**
Chosen Option : **3**

Q.13 Which two numbers need to be interchanged to make the following equation correct?

5 × 8 + 7 − 3 = 14

Ans
✗ 1. 3 and 7
✗ 2. 8 and 5
✓ 3. 8 and 3
✗ 4. 7 and 8

Question ID : **239087667**
Status : **Answered**
Chosen Option : **3**

Q.14 Five subjects, R, T, V, X and Z, are taught from Monday to Friday (not necessarily in the same order). One subject is taught on one day. Only Z is taught before R. T is taught before X. T is not taught on Wednesday. How many subjects are taught before V?

Ans
✗ 1. 1
✓ 2. 2
✗ 3. 3
✗ 4. 0

Question ID : **239087659**
Status : **Not Answered**
Chosen Option : **--**

Download More Papers From GovtJobsAlert.In

Download More Papers From GovtJobsAlert.In

Q.15 **Select the number that can replace the question mark (?) in the following series.**

8, 8, 16, 48, ?

Ans

✗ 1. 216

✗ 2. 190

✗ 3. 196

✓ 4. 192

Question ID : **239087663**
Status : **Answered**
Chosen Option : **4**

Q.16

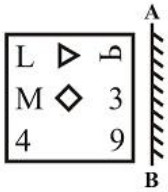

Select the correct mirror image of the given figure when the mirror is placed at line AB.

Ans

✓ 1. 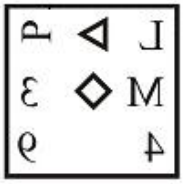

✗ 2. 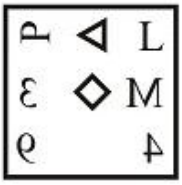

✗ 3. 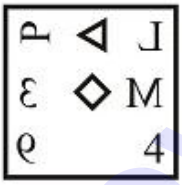

✗ 4. 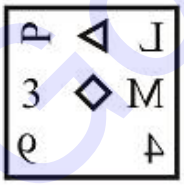

Question ID : **239087671**
Status : **Answered**
Chosen Option : **1**

Q.17 **Select the letter-pair that can replace the question mark (?) in the following series.**

MR, NU, OX, PA, ?

Ans

✗ 1. RE

✗ 2. QC

Download More Papers From GovtJobsAlert.In

Download More Papers From GovtJobsAlert.In

3. RC

4. QD

Question ID : **239087649**
Status : **Answered**
Chosen Option : **4**

Q.18 Select the option that is related to the third term in the same way as the second term is related to the first term.

Cloth : Mill :: Crop : ?

Ans

1. Field

2. Factory

3. Press

4. Maize

Question ID : **239087650**
Status : **Answered**
Chosen Option : **1**

Q.19 In a certain code language, 'BOTANY' is written as 'CQWBPB'. What will be the code for 'INSECT' in that code language?

Ans

1. KQWGFX

2. JPVFEW

3. JPUFEW

4. KRWGFX

Question ID : **239087653**
Status : **Answered**
Chosen Option : **2**

Q.20 Read the given statements and conclusions carefully. Assuming that the information given in the statements is true, even if it appears to be at variance with commonly known facts, decide which of the given conclusions logically follow(s) from the statements.

Statements:
I. Some wood are chairs.
II. All chairs are mats.

Conclusions:
I. Some mats are wood.
II. Some chairs are wood.
III. All wood are mats.

Ans

1. None of the conclusions follows.

2. Only conclusion I follows.

3. Both conclusions I and II follow.

4. Both conclusions II and III follow.

Question ID : **239087661**
Status : **Answered**
Chosen Option : **3**

Q.21

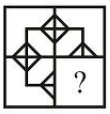

Download More Papers From GovtJobsAlert.In

Download More Papers From GovtJobsAlert.In

Study the given pattern carefully and select the figure that will complete the pattern given in the question figure.

Ans

✗ 1. 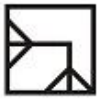

✗ 2. 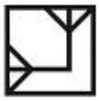

✗ 3. 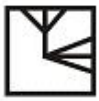

✓ 4. 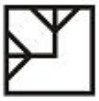

Question ID : **239087669**
Status : **Answered**
Chosen Option : **4**

Q.22 Study the given pattern carefully and select the number that can replace the question mark (?) in it.

3 4 7
6 4 2
3 2 5
15 12 ?

Ans

✗ 1. 41

✗ 2. 43

✓ 3. 37

✗ 4. 31

Question ID : **239087665**
Status : **Answered**
Chosen Option : **3**

Q.23 Select the option that is related to the third number in the same way as the second number is related to the first number.

17 : 289 :: 31 : ?

Ans

✗ 1. 1021

✗ 2. 941

✓ 3. 961

✗ 4. 1089

Question ID : **239087664**
Status : **Answered**
Chosen Option : **3**

Q.24 Select the number that can replace the question mark (?) in the following series.

279, 277, 273, 267, ?

Ans

✓ 1. 259

Download More Papers From GovtJobsAlert.In

Download More Papers From GovtJobsAlert.In

✗ 2. 263

✗ 3. 261

✗ 4. 257

Question ID : **239087662**
Status : **Answered**
Chosen Option : **1**

Q.25

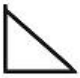

Select the option in which the given figure is embedded. (Rotation not allowed)

Ans

✗ 1. 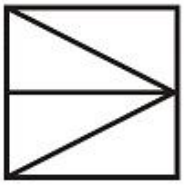

✗ 2. 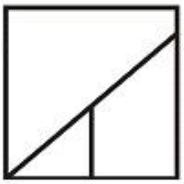

✗ 3. 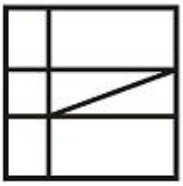

✓ 4. 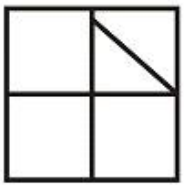

Question ID : **239087670**
Status : **Answered**
Chosen Option : **4**

Section : **Numerical Aptitude**

Q.1 The volume of a right circular cone is 1232 cm^3 and its height is 24 cm. What is its curved surface area?

(Take $\pi = \frac{22}{7}$)

Ans

✗ 1. 354 cm^2

✗ 2. 604 cm^2

✓ 3. 550 cm^2

✗ 4. 430 cm^2

Question ID : **239087795**
Status : **Not Answered**

Download More Papers From GovtJobsAlert.In

Download More Papers From GovtJobsAlert.In

Chosen Option : --

Q.2 A, B and C, working alone can do a piece of work in 12, 24 and 36 days respectively. They work together and get ₹3850 for completing the work. What is the difference in shares of B and C?

Ans
1. ₹1050
2. ₹350 ✔
3. ₹700
4. ₹1400

Question ID : **239087790**
Status : **Answered**
Chosen Option : **2**

Q.3

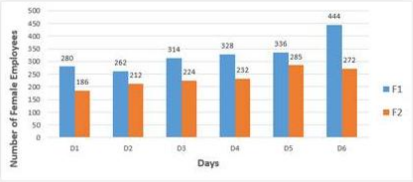

The Bar graph given below presents the number of female employees working in two factories on six different days of a week.

What is the difference (correct up to two decimal places) in the average number of females working per day in a factory F1 and the average number of females working per day in a factory F2?

Ans
1. 87.33
2. 125.33
3. 92.17 ✔
4. 96.25

Question ID : **239087796**
Status : **Not Answered**
Chosen Option : **--**

Q.4 The side of an equilateral triangle is 4 cm. What is its area?

Ans
1. $6\sqrt{3}$ cm^2
2. $8\sqrt{3}$ cm^2
3. $4\sqrt{3}$ cm^2 ✔
4. $9\sqrt{3}$ cm^2

Question ID : **239087794**
Status : **Answered**
Chosen Option : **3**

Q.5 The monthly incomes of A and B are in the ratio 3 : 4 and the ratio of their monthly expenditures is 2 : 3. If each saves ₹4000 per month, then what is the income of B?

Ans
1. ₹20000
2. ₹12000
3. ₹16000 ✔
4. ₹14000

Download More Papers From GovtJobsAlert.In

Download More Papers From GovtJobsAlert.In

Question ID : **239087785**
Status : **Answered**
Chosen Option : **3**

Q.6 A is 20% more than B. B is 25% more than C. C is how much percent less than A?

Ans
✔ 1. 33.33%
✘ 2. 50%
✘ 3. 37.5%
✘ 4. 66.66%

Question ID : **239087781**
Status : **Answered**
Chosen Option : **1**

Q.7

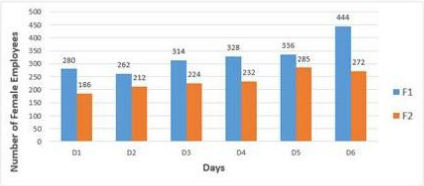

The Bar graph given below presents the number of female employees working in two factories on six different days of a week.

On which day the number of female workers in the factories F1 and F2, taken together, is the second highest?

Ans
✘ 1. D3
✘ 2. D6
✔ 3. D5
✘ 4. D4

Question ID : **239087798**
Status : **Answered**
Chosen Option : **3**

Q.8

What is the value of $\dfrac{\frac{3}{4}\div\frac{9}{32}+\frac{4}{3}\times\frac{2}{3}of\frac{27}{16}}{\frac{1}{2}\times\left(\frac{8}{3}-2\right)\div\frac{4}{9}+\left(\frac{1}{3}+\frac{1}{6}\right)}$?

Ans
✔ 1. $\frac{10}{3}$
✘ 2. $\frac{13}{2}$
✘ 3. $\frac{25}{2}$
✘ 4. $\frac{31}{2}$

Question ID : **239087776**
Status : **Not Answered**
Chosen Option : **--**

Q.9 A ribbon of uniform width and length l is wound around a right circular cylinder to completely cover its curved surface. If the circumference of the base of the cylinder is c, then the number of turns of the ribbon around the cylinder is:

Ans

Download More Papers From GovtJobsAlert.In

Download More Papers From GovtJobsAlert.In

✗ 1. $\frac{l}{4c}$

✗ 2. $\frac{2l}{c}$

✓ 3. $\frac{l}{c}$

✗ 4. $\frac{l}{2c}$

Question ID : **239087793**
Status : **Not Answered**
Chosen Option : **--**

Q.10 The simple interest on a certain sum for two years at the rate of 20% per annum is ₹250. What is the compound interest (compounded annually) on the same sum for the same period at the same rate of interest?

Ans

✓ 1. ₹275

✗ 2. ₹550

✗ 3. ₹750

✗ 4. ₹900

Question ID : **239087787**
Status : **Not Answered**
Chosen Option : **--**

Q.11 The average speed of a car is 600 metres/minute. How much slower (in metres/second) does the car run than a sprinter who covers 100 metres in 9.6 seconds?

Ans

✗ 1. $\frac{1}{2}$

✗ 2. $\frac{5}{24}$

✗ 3. $\frac{7}{12}$

✓ 4. $\frac{5}{12}$

Question ID : **239087791**
Status : **Not Answered**
Chosen Option : **--**

Q.12 Average age of mother and father is 28 years. Average age of mother, father and their child is 20 years. What is the age of child?

Ans

✗ 1. 6 years

✓ 2. 4 years

✗ 3. 5 years

✗ 4. 3 years

Question ID : **239087778**
Status : **Answered**
Chosen Option : **2**

Q.13

Download More Papers From GovtJobsAlert.In

Download More Papers From GovtJobsAlert.In

A mixture contains milk and water in the ratio 4 : 3 (by volume). If 4 litres water is added to it, then the ratio becomes 1 : 1. What is the quantity of milk in the initial mixture?

Ans
1. 20 litres
2. 16 litres
3. 12 litres
4. 18 litres

Question ID : **239087786**
Status : **Answered**
Chosen Option : **2**

Q.14 A bag contains coins of 1 rupee, 50 paise and 25 paise in the ratio of 1 : 2 : 4. If the total money in the bag is ₹225, then how many 50 paise coins are there?

Ans
1. 200
2. 175
3. 150
4. 125

Question ID : **239087784**
Status : **Answered**
Chosen Option : **3**

Q.15 A sum of ₹2000 is invested at compound interest (compounding annually). If the rate of interest is 10% per annum, then what will be the amount after 30 months?

Ans
1. ₹2532
2. ₹2524
3. ₹2541
4. ₹2538

Question ID : **239087788**
Status : **Not Answered**
Chosen Option : **--**

Q.16 A train takes 1 minute to cross a stationary pole. How much time (in seconds) will it take to cross a bridge whose length is twice that of the train?

Ans
1. 180
2. 120
3. 150
4. 90

Question ID : **239087792**
Status : **Answered**
Chosen Option : **2**

Q.17 What is the value of $\frac{3 \text{ of } 24 \div 8 \times 3 + 4 \div 2 - 4 \times 5}{36 \div 12 \times 4 \div 2 + 5 \times (6-4)}$?

Ans
1. $\frac{9}{16}$
2. $\frac{8}{15}$

Download More Papers From GovtJobsAlert.In

Download More Papers From GovtJobsAlert.In

✗ 3. $\frac{3}{4}$

✗ 4. $\frac{3}{10}$

Question ID : **239087775**
Status : **Answered**
Chosen Option : **1**

Q.18 Article 1 is sold for ₹180. Article 2 is sold for ₹240. The profit on article 1 is 20% and loss on article 2 is 20%. What is the sum of cost prices of the two articles?

Ans

✗ 1. ₹480

✗ 2. ₹520

✓ 3. ₹450

✗ 4. ₹400

Question ID : **239087783**
Status : **Answered**
Chosen Option : **3**

Q.19 The average of 4 numbers is 9. If another number 14 is included, then what is the new average?

Ans

✗ 1. 9

✓ 2. 10

✗ 3. 10.5

✗ 4. 9.5

Question ID : **239087777**
Status : **Answered**
Chosen Option : **2**

Q.20 10 men working 8 hours day can do a work in 30 days. In how many days will 12 men working 4 hours a day take do the same work?

Ans

✗ 1. 40 days

✗ 2. 60 days

✓ 3. 50 days

✗ 4. 30 days

Question ID : **239087789**
Status : **Answered**
Chosen Option : **3**

Q.21

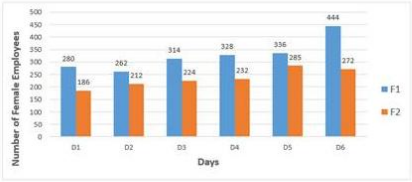

The Bar graph given below presents the number of female employees working in two factories on six different days of a week.

What is the ratio of the average number of females working in factory F2 per day during Days D1, D2, D3 to the average number of females working in factory F1 per day during days D4, D5, D6?

Download More Papers From GovtJobsAlert.In

Download More Papers From GovtJobsAlert.In

Ans
1. 1964 : 1411
2. 554 : 311
3. 311 : 554
4. 1411 : 1964

Question ID : **239087797**
Status : **Answered**
Chosen Option : **3**

Q.22 An article is sold at two successive discounts of 10% and 20%. If the selling price is ₹1080, then what is the marked price?

Ans
1. ₹1500
2. ₹1400
3. ₹1600
4. ₹1300

Question ID : **239087779**
Status : **Answered**
Chosen Option : **1**

Q.23 What is the largest four-digit number, which is divisible by 32, 40, 36 and 48?

Ans
1. 8640
2. 9120
3. 9220
4. 8820

Question ID : **239087774**
Status : **Answered**
Chosen Option : **1**

Q.24 An article is sold at 22.5% profit. What is the ratio of the cost price to the selling price?

Ans
1. 40 : 49
2. 34 : 63
3. 39 : 69
4. 31 : 57

Question ID : **239087782**
Status : **Answered**
Chosen Option : **1**

Q.25 What is the median of the given data?
6, 2, 3, 5, 9, 4, 8, 7

Ans
1. 5.5
2. 5
3. 6
4. 6.5

Download More Papers From GovtJobsAlert.In

Download More Papers From GovtJobsAlert.In

Question ID : **239087780**
Status : **Answered**
Chosen Option : **1**

Section : **General awareness**

Q.1 Which of the following books is NOT written by Chetan Bhagat?

Ans
✗ 1. Making India Awesome
✓ 2. Wise and Otherwise
✗ 3. One Indian Girl
✗ 4. Revolution 2020

Question ID : **239087531**
Status : **Not Answered**
Chosen Option : **--**

Q.2 Which of the following State Government approved an amendment to factories Act 1948 in June 2019?

Ans
✓ 1. Goa
✗ 2. Kerala
✗ 3. Maharashtra
✗ 4. Gujarat

Question ID : **239087535**
Status : **Not Answered**
Chosen Option : **--**

Q.3 In 15th century, who among the following was one of the leading proponents of Vaishnavism in Assam?

Ans
✗ 1. Jayadeva
✓ 2. Shankaradeva
✗ 3. Raidas
✗ 4. Ghasidas

Question ID : **239087546**
Status : **Answered**
Chosen Option : **1**

Q.4 Which of the following is the highest peak of Eastern Ghats?

Ans
✗ 1. Kolaribetta
✗ 2. Anamudi
✓ 3. Mahendragiri
✗ 4. Doddabetta

Question ID : **239087544**
Status : **Answered**
Chosen Option : **2**

Q.5 Who among the following is NOT a Bharat Ratana awardee?

Ans
✗ 1. M.G.Ramachandran

Download More Papers From GovtJobsAlert.In

Download More Papers From GovtJobsAlert.In

✗ 2. Vinoba Bhave

✗ 3. Morarji Desai

✓ 4. Shyam Prasad Mukherjee

Question ID : **239087530**
Status : **Answered**
Chosen Option : **4**

Q.6 How many watts are there in one horsepower?

Ans

✓ 1. 746 Watt

✗ 2. 766 Watt

✗ 3. 756 Watt

✗ 4. 736 Watt

Question ID : **239087541**
Status : **Answered**
Chosen Option : **1**

Q.7 Which of the following Stupa is declared as 'protected area of national importance' in 2019?

Ans

✗ 1. Dhamekh Stupa

✗ 2. Ramabhar Stupa

✗ 3. Kesaria Stupa

✓ 4. Chaukhandi Stupa

Question ID : **239087524**
Status : **Not Answered**
Chosen Option : **--**

Q.8 Which gas is produced when metal reacts with dilute acids?

Ans

✗ 1. Oxygen

✗ 2. Carbon Dioxide

✗ 3. Nitrogen

✓ 4. Hydrogen

Question ID : **239087538**
Status : **Not Answered**
Chosen Option : **--**

Q.9 "Long walk to Freedom" is the autobiography of _____.

Ans

✗ 1. Abrahim Lincoln

✓ 2. Nelson Mandela

✗ 3. John F Kennedy

✗ 4. Kofi Annan

Question ID : **239087529**
Status : **Not Answered**
Chosen Option : **--**

Q.10 On which of the following river 'Nagarjuna Sagar Dam' is situated?

Download More Papers From GovtJobsAlert.In

Download More Papers From GovtJobsAlert.In

Ans
1. Godavari
2. Cauvery
3. Mahanadi
4. Krishna

Question ID : **239087545**
Status : **Answered**
Chosen Option : **1**

Q.11 Which of the following eye part is 3D printed by Scientists in 2018?

Ans
1. Lens
2. Iris
3. Retina
4. Cornea

Question ID : **239087542**
Status : **Not Answered**
Chosen Option : **--**

Q.12 Who among the following becomes the fastest batsman to reach 20,000 international runs?

Ans
1. Shikhar Dhawan
2. Virat Kohli
3. Rohit Sharma
4. MS Dhoni

Question ID : **239087527**
Status : **Answered**
Chosen Option : **2**

Q.13 Which of the following plant is Bryophyte?

Ans
1. Fern
2. Algae
3. Moss
4. Cycas

Question ID : **239087539**
Status : **Answered**
Chosen Option : **1**

Q.14 As of June 2019,who is the President of Indian Olympic Association?

Ans
1. Narayan Ramachandran
2. Rajeev Mehta
3. Abhay Singh Chautala
4. Narendra Batra

Question ID : **239087528**
Status : **Answered**
Chosen Option : **4**

Download More Papers From GovtJobsAlert.In

Download More Papers From GovtJobsAlert.In

Q.15 What was the name of India's lone female orangutan who died in the zoo of Odisha?

Ans
1. Pinny
2. Binny
3. Ginny
4. Tinny

Question ID : **239087540**
Status : **Not Answered**
Chosen Option : **--**

Q.16 In the context of medieval India, which of the following pairs is correct?

Ans
1. Duarte Barbosa - Portugal
2. Al-Biruni -Turkey
3. Francois Bernier - Spain
4. Marco Polo - Morocco

Question ID : **239087548**
Status : **Not Answered**
Chosen Option : **--**

Q.17 From which country the Indian Constitution borrowed the provision of Power of Judicial Review and independence of the judiciary?

Ans
1. Japan
2. Australia
3. Germany
4. USA

Question ID : **239087537**
Status : **Answered**
Chosen Option : **4**

Q.18 Where is the headquarters of 'Bank of Baroda'situated?

Ans
1. Kolkata
2. Mumbai
3. Vadodara
4. Pune

Question ID : **239087532**
Status : **Answered**
Chosen Option : **3**

Q.19 Who among the following is a flute player?

Ans
1. Ravi Shankar
2. Hariprasad Chaurasia
3. Shiv Kumar Sharma
4. Zakir Hussain

Question ID : **239087525**
Status : **Answered**

Download More Papers From GovtJobsAlert.In

Download More Papers From GovtJobsAlert.In

Chosen Option : **1**

Q.20 According to the Union Budget 2019, the Custom Duty on Gold and other precious metals hiked from 10% to _____.

Ans
1. 0.105
2. 0.12
3. 0.125
4. 0.11

Question ID : **239087533**
Status : **Not Answered**
Chosen Option : **--**

Q.21 In which of the following states of India is the Moatsu festival celebrated?

Ans
1. Nagaland
2. Tripura
3. Assam
4. West Bengal

Question ID : **239087526**
Status : **Not Answered**
Chosen Option : **--**

Q.22 The tagline of The UCO Bank is:

Ans
1. Good People to bank with
2. Where every individual is committed
3. Honors Your Trust
4. Faithful And Friendly

Question ID : **239087534**
Status : **Not Answered**
Chosen Option : **--**

Q.23 Which article of Indian Constitution constitutes Abolition of Untouchability?

Ans
1. Article 25
2. Article 16
3. Article 17
4. Article 21

Question ID : **239087536**
Status : **Answered**
Chosen Option : **3**

Q.24 As of 2018, the largest producer of cocoa bean is _____.

Ans
1. Cuba
2. India
3. Ivory Coast
4. Brazil

Download More Papers From GovtJobsAlert.In

Download More Papers From GovtJobsAlert.In

Question ID : **239087543**
Status : **Not Answered**
Chosen Option : **--**

Q.25 During Mughal period, the Sanskrit Mahabharata was translated into Persian as:

Ans

✗ 1. Sahanama

✓ 2. Razmnama

✗ 3. Tutinama

✗ 4. Badashahnama

Question ID : **239087547**
Status : **Not Answered**
Chosen Option : **--**

GovtJobsAlert.In

Download More Papers From GovtJobsAlert.In