Download More Papers From GovtJobsAlert.In

Section : **General English**

Q.1 Select the most appropriate meaning of the given idiom
Strike while the iron is hot

Ans
✔ 1. To act at the right time
✘ 2. To do something unimportant
✘ 3. To wait for someone
✘ 4. To cry all the time

Question ID : **2390874107**
Status : **Answered**
Chosen Option : **1**

Q.2 Select the correctly spelt word.

Ans
✘ 1. Nocturnel
✘ 2. Nocternal
✘ 3. Nocturenal
✔ 4. Nocturnal

Question ID : **2390874111**
Status : **Answered**
Chosen Option : **4**

Q.3 Select the most appropriate option to fill in the blank and make a grammatically correct sentence.
Simran was reading a book _____ waiting for the bus.

Ans
✔ 1. while
✘ 2. at
✘ 3. from
✘ 4. during

Question ID : **2390874095**
Status : **Answered**
Chosen Option : **1**

Q.4 Select the most appropriate option to fill in the blank and make a grammatically correct sentence.
People tend to turn a blind eye _____ crime against women.

Ans
✔ 1. to
✘ 2. in

GovtJobsAlert.In

Download More Papers From GovtJobsAlert.In

Download More Papers From GovtJobsAlert.In

3. on

4. at

Question ID : **2390874094**
Status : **Answered**
Chosen Option : **3**

Q.5 Select the most appropriate meaning of the given idiom
Jump on the bandwagon

Ans

1. To take a long ride
2. To join a popular trend
3. To insult someone
4. To trust someone blindly

Question ID : **2390874106**
Status : **Answered**
Chosen Option : **2**

Q.6 Select the most appropriate antonym of the word
Fickle

Ans

1. Mild
2. Hasty
3. Constant
4. Feeble

Question ID : **2390874104**
Status : **Answered**
Chosen Option : **3**

Q.7 Select the most appropriate word for the given group of words.
A gentle song sung to put a child to sleep.

Ans

1. Lullaby
2. Laurel
3. Lyric
4. Lyre

Question ID : **2390874108**
Status : **Answered**
Chosen Option : **1**

Q.8 Select the most appropriate antonym of the word
Vile

Ans

1. decent
2. Crafty
3. Horrid
4. Evil

Question ID : **2390874105**
Status : **Answered**
Chosen Option : **1**

GovtJobsAlert.In

Download More Papers From GovtJobsAlert.In

Download More Papers From GovtJobsAlert.In

Q.9 **Select the most appropriate word for the given group of words.**
Friendly and welcoming to visitors.

Ans
- ✗ 1. Hostel
- ✗ 2. Hostile
- ✓ 3. Hospitable
- ✗ 4. Hospital

Question ID : **2390874109**
Status : **Answered**
Chosen Option : **3**

Q.10 **Identify the segment in the sentence which contains the grammatical error.**
Jaya asked Sushmita to reminds her about the meeting.

Ans
- ✓ 1. Sushmita to reminds
- ✗ 2. the meeting
- ✗ 3. Jaya asked
- ✗ 4. her about

Question ID : **2390874089**
Status : **Answered**
Chosen Option : **1**

Q.11 **Select the most appropriate option to substitute the underlined segment in the given sentence. If there is no need to substitute it, select No improvement.**

Rashmi is not only smart <u>but very beautiful.</u>

Ans
- ✗ 1. but beautiful
- ✗ 2. No improvement
- ✓ 3. but also very beautiful
- ✗ 4. very beautiful

Question ID : **2390874092**
Status : **Answered**
Chosen Option : **3**

Q.12 **Select the most appropriate option to substitute the underlined segment in the given sentence. If there is no need to substitute it, select No improvement.**

Vivek was astonished <u>at his failure</u> in the exam.

Ans
- ✗ 1. at his failing
- ✗ 2. in his failure
- ✓ 3. No improvement
- ✗ 4. in his failing

Question ID : **2390874093**
Status : **Answered**
Chosen Option : **3**

Q.13 **Identify the segment in the sentence which contains the grammatical error.**
The robbers broke in the house at night.

Ans
- ✗ 1. at night

GovtJobsAlert.In

Download More Papers From GovtJobsAlert.In

Download More Papers From GovtJobsAlert.In

✔ 2. broke in

✘ 3. the house

✘ 4. The robbers

Question ID : **2390874090**
Status : **Answered**
Chosen Option : **4**

Q.14 Select the most appropriate option to substitute the underlined segment in the given sentence. If there is no need to substitute it, select No improvement.

I'll be at the parlour near 5 p.m.

Ans

✔ 1. till

✘ 2. along

✘ 3. unless

✘ 4. No improvement

Question ID : **2390874091**
Status : **Answered**
Chosen Option : **1**

Q.15 Select the most appropriate option to fill in the blank and make a grammatically correct sentence.

Seema gave her teacher a beautiful _____ of pink roses on Teachers' Day.

Ans

✘ 1. reed

✘ 2. wreath

✘ 3. grove

✔ 4. bouquet

Question ID : **2390874113**
Status : **Answered**
Chosen Option : **4**

Comprehension:

In the following passage some words have been deleted. Fill in the blanks with the help of the alternatives given. Select the most appropriate option for each blank.

Scarcity is not created by war; (1)_____ is a permanent characteristic of all human (2)_____ and has been faced by the whole human (3)_____. It springs from the fact that the material resources of the world are (4)_____ and that our ability to make use of those resources is even more limited (5)_____ our ignorance.

SubQuestion No : 16

Q.16 Select the most appropriate option to fill in blank No.1.

Ans

✘ 1. there

✘ 2. those

✔ 3. it

✘ 4. these

Question ID : **2390874097**
Status : **Answered**
Chosen Option : **3**

Download More Papers From GovtJobsAlert.In

Download More Papers From GovtJobsAlert.In

Comprehension:

In the following passage some words have been deleted. Fill in the blanks with the help of the alternatives given. Select the most appropriate option for each blank.

Scarcity is not created by war; (1)_____ is a permanent characteristic of all human (2)_____ and has been faced by the whole human (3)_____. It springs from the fact that the material resources of the world are (4)_____ and that our ability to make use of those resources is even more limited (5)_____ our ignorance.

SubQuestion No : 17

Q.17 Select the most appropriate option to fill in blank No.2.

Ans

✗ 1. behaviour

✓ 2. societies

✗ 3. cities

✗ 4. nations

Question ID : **2390874098**
Status : **Answered**
Chosen Option : **1**

Comprehension:

In the following passage some words have been deleted. Fill in the blanks with the help of the alternatives given. Select the most appropriate option for each blank.

Scarcity is not created by war; (1)_____ is a permanent characteristic of all human (2)_____ and has been faced by the whole human (3)_____. It springs from the fact that the material resources of the world are (4)_____ and that our ability to make use of those resources is even more limited (5)_____ our ignorance.

SubQuestion No : 18

Q.18 Select the most appropriate option to fill in blank No.3.

Ans

✗ 1. space

✗ 2. kingdom

✗ 3. beings

✓ 4. race

Question ID : **2390874099**
Status : **Answered**
Chosen Option : **4**

Comprehension:

In the following passage some words have been deleted. Fill in the blanks with the help of the alternatives given. Select the most appropriate option for each blank.

Scarcity is not created by war; (1)_____ is a permanent characteristic of all human (2)_____ and has been faced by the whole human (3)_____. It springs from the fact that the material resources of the world are (4)_____ and that our ability to make use of those resources is even more limited (5)_____ our ignorance.

SubQuestion No : 19

Q.19 Select the most appropriate option to fill in blank No.4.

Ans

✗ 1. restricted

✓ 2. limited

✗ 3. increased

✗ 4. declined

Question ID : **2390874100**
Status : **Answered**

Download More Papers From GovtJobsAlert.In

Download More Papers From GovtJobsAlert.In

Chosen Option : **2**

Comprehension:

In the following passage some words have been deleted. Fill in the blanks with the help of the alternatives given. Select the most appropriate option for each blank.

Scarcity is not created by war; (1)_____ is a permanent characteristic of all human (2)_____ and has been faced by the whole human (3)_____. It springs from the fact that the material resources of the world are (4)_____ and that our ability to make use of those resources is even more limited (5)_____ our ignorance.

SubQuestion No : 20

Q.20 Select the most appropriate option to fill in blank No.5.

Ans

✗ 1. from

✗ 2. for

✗ 3. of

✓ 4. by

Question ID : **2390874101**
Status : **Answered**
Chosen Option : **2**

Q.21 Identify the segment in the sentence which contains the grammatical error.
If I knew about him before I will have recommended him.

Ans

✓ 1. I will have

✗ 2. recommended him

✗ 3. If I knew

✗ 4. about him before

Question ID : **2390874088**
Status : **Answered**
Chosen Option : **1**

Q.22 Select the most appropriate synonym of the given word
Recently

Ans

✗ 1. Usually

✓ 2. Lately

✗ 3. Immediately

✗ 4. Normally

Question ID : **2390874103**
Status : **Answered**
Chosen Option : **3**

Q.23 Select the correctly spelt word.

Ans

✗ 1. Addres

✗ 2. Adrress

✓ 3. Address

✗ 4. Adress

Question ID : **2390874110**
Status : **Answered**
Chosen Option : **3**

Download More Papers From GovtJobsAlert.In

Download More Papers From GovtJobsAlert.In

Q.24 **Select the most appropriate option to fill in the blank and make a grammatically correct sentence.**

For many, The Lion King is _____ as a childhood memory.

Ans

✗ 1. invested

✗ 2. inherited

✗ 3. deposited

✓ 4. treasured

Question ID : **2390874112**
Status : **Answered**
Chosen Option : **2**

Q.25 **Select the most appropriate synonym of the given word**
Encumbrance

Ans

✗ 1. Despair

✗ 2. Stimulant

✗ 3. Destroy

✓ 4. Obstacle

Question ID : **2390874102**
Status : **Not Answered**
Chosen Option : **--**

Section : **General Intelligence & Reasoning**

Q.1

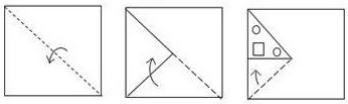

A piece of paper is folded and cut as shown below in the question figures. Select from the given answer figures, how it will appear when unfolded.

Ans

✗ 1.

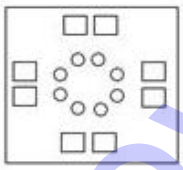

✗ 2.

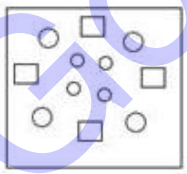

✓ 3.

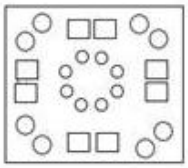

GovtJobsAlert.In

Download More Papers From GovtJobsAlert.In

Download More Papers From GovtJobsAlert.In

✗ 4. 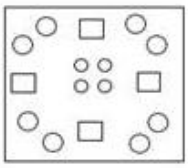

Question ID : **2390874616**
Status : **Answered**
Chosen Option : **3**

Q.2 If 'F' means '+', 'P' means 'x', 'T' means '÷' and 'K' means '-' then

40 T 8 F 16 P 4 K 13 = ?

Ans
✓ 1. 56
✗ 2. 78
✗ 3. 75
✗ 4. 69

Question ID : **2390874610**
Status : **Answered**
Chosen Option : **1**

Q.3 If '+' means '÷', '-' means 'x', 'x' means '+' and '÷' means '-', then what will be the value of 7 - 2 x 14 ÷ 96 + 12 = ?

Ans
✗ 1. -8
✗ 2. 8
✗ 3. 36
✓ 4. 20

Question ID : **2390874611**
Status : **Answered**
Chosen Option : **4**

Q.4 In a certain code language 'STAY' is written as '19403100'. How is 'HOUR' written in that code language?

Ans
✓ 1. 8306372
✗ 2. 8456478
✗ 3. 8456372
✗ 4. 8306072

Question ID : **2390874599**
Status : **Not Attempted and Marked For Review**
Chosen Option : **--**

Q.5

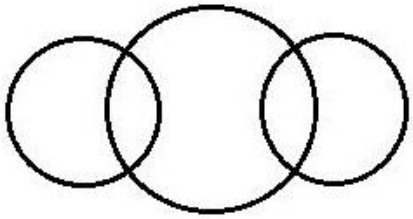

GovtJobsAlert.In

Download More Papers From GovtJobsAlert.In

Download More Papers From GovtJobsAlert.In

Select the Venn diagram that best represents the given set of classes.

Ans
1. Water, Salt, Soda
2. Man, Teacher, Tool
3. Principal, Man, Woman
4. Boy, Girl, Groom

Question ID : **2390874617**
Status : **Answered**
Chosen Option : **3**

Q.6 If A = 1 and ANT = 105 then ASK = ?

Ans
1. 99
2. 93
3. 96
4. 91

Question ID : **2390874600**
Status : **Not Attempted and Marked For Review**
Chosen Option : **--**

Q.7 Select the set in which the numbers are related in the same way as are the numbers of the following set.

(4, 9, 37)

Ans
1. (9, 19, 77)
2. (5, 12, 46)
3. (6, 13, 51)
4. (7, 15, 62)

Question ID : **2390874609**
Status : **Not Attempted and Marked For Review**
Chosen Option : **--**

Q.8 Select the term that will complete the following letter series.

QN, RP, TS, WW, _____, FH

Ans
1. YC
2. XB
3. AC
4. AB

GovtJobsAlert.In

Download More Papers From GovtJobsAlert.In

Download More Papers From GovtJobsAlert.In

Question ID : **2390874593**
Status : **Answered**
Chosen Option : **4**

Q.9 **In a certain language if 'HAMMER' is coded as '8#66$*' and 'DISTRICT' is coded as '7&51*&21', then state which the correct code for below word is.**

'MERCI'

Ans

✗ 1. 6#*21

✗ 2. 6#*24

✓ 3. 6$*2&

✗ 4. 6$*24

Question ID : **2390874597**
Status : **Answered**
Chosen Option : **3**

Q.10

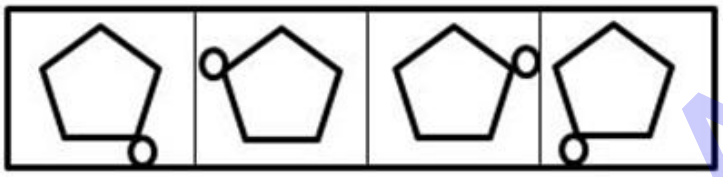

Select the figure that will come next in the following series.

Ans

✗ 1. 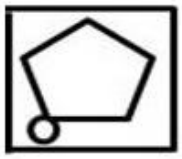

✓ 2. 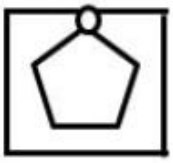

✗ 3. 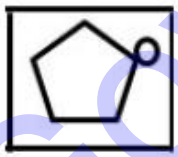

✗ 4. 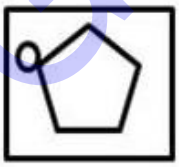

Question ID : **2390874612**
Status : **Answered**
Chosen Option : **2**

Q.11

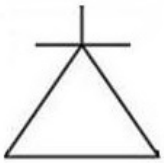

Download More Papers From GovtJobsAlert.In

Download More Papers From GovtJobsAlert.In

Select the option in which the given figure is embedded. (Rotation is not allowed)

Ans

✗ 1. 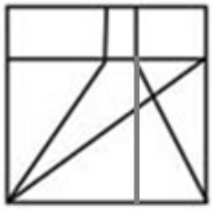

✗ 2. 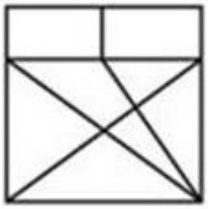

✗ 3. 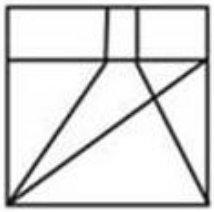

✓ 4. 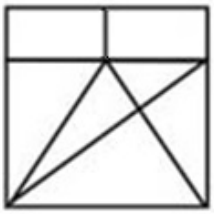

Question ID : **2390874614**
Status : **Answered**
Chosen Option : **4**

Q.12 Select the option that is related to the third term in the same way as the second term is related to the first term.

35: 34 :: 76: ?

Ans

✗ 1. 42

✗ 2. 62

✓ 3. 85

✗ 4. 80

Question ID : **2390874608**
Status : **Not Attempted and Marked For Review**
Chosen Option : **--**

Q.13 Select the correct option that will complete the series.

1, 3, 9, 31, ____, 651

Download More Papers From GovtJobsAlert.In

Download More Papers From GovtJobsAlert.In

Ans
1. 109
2. 97
3. 127
4. 129

Question ID : **2390874606**
Status : **Answered**
Chosen Option : **4**

Q.14 **(i) K, L, M, N, O, P and Q are sitting around a circular table facing the centre.**
(ii) L sits between N and O.
(iii) K is third to the left of O.
(iv) Q is second to the left of M who is to the immediate left of P.

Which of the following pairs has the first person sitting to the immediate left of the second person?

Ans
1. LN
2. QN
3. LO
4. MK

Question ID : **2390874601**
Status : **Not Attempted and Marked For Review**
Chosen Option : **--**

Q.15 **If in a certain language if 'ADETP' is coded as 'DGHWS', and 'GVMN' is written as 'JYPQ', How is 'DTPQUV' written in that code?**

Ans
1. GQSTYX
2. GQRTXY
3. GWSTXY
4. GSQTYX

Question ID : **2390874598**
Status : **Answered**
Chosen Option : **3**

Q.16 **'Cattle' is related to 'Herd' in the same way as 'Player' is related to _____.**

Ans
1. Medal
2. Gang
3. Team
4. Tournament

Question ID : **2390874594**
Status : **Answered**
Chosen Option : **3**

Q.17 **The statements below are followed by two conclusions labelled I and II. Assuming that the information in the statements is true, even if it appears to be at variance with generally established facts, decide which conclusion(s) logically and definitely follow(s) from the information given in the statements.**

Statement:
I. All flowers are trees.

Download More Papers From GovtJobsAlert.In

Download More Papers From GovtJobsAlert.In

II. All trees are fruits.

Conclusions:
I. Some fruits are flowers.
II. All flowers are fruits.

Ans
1. Either conclusion I or II follows.
2. Both conclusions I and II follow.
3. Only conclusion I follows.
4. Only conclusion II follows.

Question ID : **2390874604**
Status : **Answered**
Chosen Option : **2**

Q.18 Two statements are given, followed by two conclusions numbered I and II. Assuming the statements to be true, even if they seem to be at variance with commonly known facts, decide which of the conclusions logically follow(s) from the statements.

Statements:
A. Some drivers are racers.
B. Some racers are pilots.

Conclusions:
I. Some pilots are drivers.
II. No pilot is a driver.

Ans
1. Only conclusion II follows.
2. Only conclusion I follows.
3. Neither conclusion I nor II follows.
4. Either conclusion I or II follows.

Question ID : **2390874605**
Status : **Answered**
Chosen Option : **3**

Q.19 A is taller than F, who is shorter than three persons. C is shorter than D, who is the tallest. B is taller than E. C is neither shorter than F nor taller than A. Who is the second shortest person among the given?

Ans
1. C
2. A
3. E
4. B

Question ID : **2390874603**
Status : **Answered**
Chosen Option : **4**

Q.20

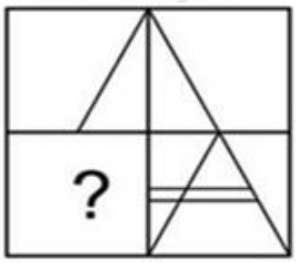

GovtJobsAlert.In

Download More Papers From GovtJobsAlert.In

Download More Papers From GovtJobsAlert.In

Select the correct option to complete the following pattern.

Ans

✔ 1. 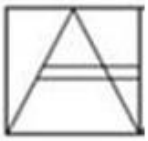

✘ 2. 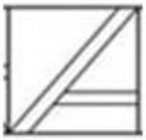

✘ 3. 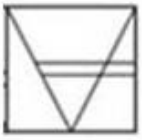

✘ 4. 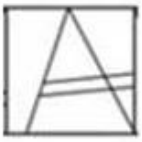

Question ID : **2390874613**
Status : **Answered**
Chosen Option : **1**

Q.21 P, Q, R, S, T, U are 6 persons sitting in a straight line facing north but not in the same order. There are two persons sitting between the P and T. S is to the immediate right of P. R is at the extreme right. Q is second to the left of P .U is sitting between Q & P. Who is sitting at the left end?

Ans

✘ 1. S

✔ 2. T

✘ 3. Q

✘ 4. P

Question ID : **2390874602**
Status : **Answered**
Chosen Option : **2**

Q.22 Select the option that is related to the third term in the same way as the second term is related to the first term..

SHOW : OWHS :: FOUL : ?

Ans

✔ 1. ULOF

GovtJobsAlert.In

Download More Papers From GovtJobsAlert.In

Download More Papers From GovtJobsAlert.In

2. UOFL

3. ULFO

4. UFOL

Question ID : **2390874595**
Status : **Answered**
Chosen Option : **1**

Q.23 Select the number that can replace the question mark (?) in the following series.

4, 2, 2, 3, 6, ?

Ans

1. 3

2. 6

3. 12

4. 15

Question ID : **2390874607**
Status : **Not Attempted and Marked For Review**
Chosen Option : **--**

Q.24

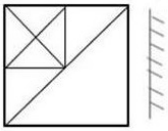

Choose the option that most closely resembles the mirror image of the given word when mirror is placed at right side.

Ans

1. 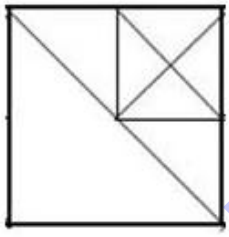

2. 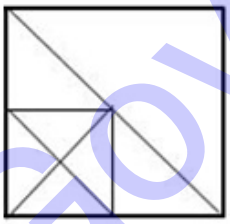

3. 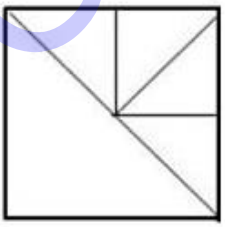

GovtJobsAlert.In

Download More Papers From GovtJobsAlert.In

Download More Papers From GovtJobsAlert.In

✗ 4. 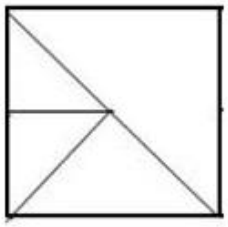

Question ID : **2390874615**
Status : **Answered**
Chosen Option : **1**

Q.25 Select the option that is related to the third term in the same way as the second term is related to the first term..

Eea : aEE : : Ppb : ?

Ans
✓ 1. bPP
✗ 2. EEA
✗ 3. ppp
✗ 4. BBp

Question ID : **2390874596**
Status : **Answered**
Chosen Option : **1**

Section : **Numerical Aptitude**

Q.1 Two trains cross each other in 12 seconds, when they travel in opposite directions and they take 60 seconds when they travel in the same direction. The possible speeds of the trains, (in m/sec), can be:

Ans
✗ 1. 15, 45
✗ 2. 18, 40
✗ 3. 15, 30
✓ 4. 20, 30

Question ID : **2390873903**
Status : **Answered**
Chosen Option : **4**

Q.2 The monthly incomes of Abhinav and Rekha are in the ratio 6:5 and their monthly expenditures are in the ratio 9:8. If the income of Abhinav is twice the expenditure of Rekha, then the ratio of savings of Abhinav and Rekha is:

Ans
✗ 1. 5 : 3
✗ 2. 23 : 18
✗ 3. 3 : 2
✓ 4. 21 : 16

Question ID : **2390873897**
Status : **Not Attempted and Marked For Review**
Chosen Option : **--**

Q.3 A person loses 20% when he sells an article for ₹230. What percentage will he gain, if he sells it for ₹339.25?

Ans
✗ 1. 15

Download More Papers From GovtJobsAlert.In

Download More Papers From GovtJobsAlert.In

✗ 2. 12

✗ 3. 20

✓ 4. 18

Question ID : **2390873893**
Status : **Not Attempted and Marked For Review**
Chosen Option : **--**

Q.4 The value of

$4 \times 2 \div 4\ of\ (4 + 4 \div 4\ of\ 4) - (4 \div 4\ of\ 2 \times 4)$ is:

Ans

✗ 1. -1

✗ 2. $6\frac{1}{2}$

✓ 3. $-\frac{26}{17}$

✗ 4. $4\frac{1}{4}$

Question ID : **2390873886**
Status : **Not Attempted and Marked For Review**
Chosen Option : **--**

Q.5 The following table shows the weight of 20 students:

Weight (in kg)	48	51	60	53	56
No. of students	6	3	2	4	5

The mode and median of the above data are, respectively:

Ans

✗ 1. 53 and 56

✗ 2. 60 and 53

✗ 3. 51 and 48

✓ 4. 48 and 53

Question ID : **2390873891**
Status : **Answered**
Chosen Option : **4**

Q.6 The value of

$\frac{1}{4} \times \frac{3}{4} \div 1\frac{1}{4}\ of\ \frac{2}{5} - \left[\frac{1}{6} \div \left\{\frac{3}{7}\ of\ \frac{14}{5} \times 1\frac{2}{3} - \left(3\frac{1}{2} - 2\frac{1}{6}\right)\right\}\right]$ is:

Ans

✗ 1. $\frac{1}{3}$

✗ 2. $\frac{2}{3}$

Download More Papers From GovtJobsAlert.In

Download More Papers From GovtJobsAlert.In

✔ 3. $\frac{1}{8}$

✘ 4. $\frac{3}{8}$

Question ID : **2390873887**
Status : **Not Answered**
Chosen Option : **--**

Q.7 Sonu decided to donate 12% of her monthly income to a charitable trust. On the day of donation, she changed her decision and donates a sum of ₹2160 which is equal to 125% of what she decided to donate earlier. Her monthly income is:

Ans

✔ 1. ₹14400

✘ 2. ₹11200

✘ 3. ₹9600

✘ 4. ₹12800

Question ID : **2390873892**
Status : **Answered**
Chosen Option : **1**

Q.8 A certain sum invested at compound interest, amounts to ₹19965 at 10% p.a. in 3 years. The same sum will amount to ₹x at the same rate in $2\frac{2}{5}$ years. If the interest is compounded yearly in both the cases, what is the value of x?

Ans

✘ 1. 18867

✘ 2. 18768

✔ 3. 18876

✘ 4. 18855

Question ID : **2390873899**
Status : **Not Answered**
Chosen Option : **--**

Q.9 The following table presents the number of units of a product produced and sold by a company during six years.

Years	No. of units (in thousands)	
	Produced	Sold
2012	320	220
2013	338	328
2014	432	380
2015	256	242
2016	504	470
2017	680	630

In which year, the production of units of the product is approximately 31.4% less than the sale of units in 2017?

Ans

✘ 1. 2012

✔ 2. 2014

✘ 3. 2016

✘ 4. 2013

Question ID : **2390873909**
Status : **Answered**
Chosen Option : **2**

Download More Papers From GovtJobsAlert.In

Download More Papers From GovtJobsAlert.In

Q.10 A cube of maximum possible volume is removed from a solid wooden sphere of radius 6 cm. The side of the cube is:

Ans
✗ 1. $3\sqrt{3}$ cm
✓ 2. $4\sqrt{3}$ cm
✗ 3. $2\sqrt{3}$ cm
✗ 4. $6\sqrt{3}$ cm

Question ID : **2390873906**
Status : **Answered**
Chosen Option : **3**

Q.11 Pipes A and B can empty a full tank in 8 and 12 hours, respectively. C is a filling pipe. All the three pipes were opened together at the same time and one-sixth of the tank got emptied in one hour. C alone can fill the tank in:

Ans
✗ 1. 20 hours
✗ 2. 30 hours
✓ 3. 24 hours
✗ 4. 25 hours

Question ID : **2390873901**
Status : **Not Attempted and Marked For Review**
Chosen Option : **--**

Q.12 The average of 21 numbers is 44. The average of first 11 numbers is 48 and that of last 11 numbers is 42. If 11th number is excluded, What is the average of the remaining numbers?

Ans
✗ 1. 43.5
✗ 2. 43
✗ 3. 42
✓ 4. 42.9

Question ID : **2390873888**
Status : **Answered**
Chosen Option : **4**

Q.13 The marked price of an article is ₹x. After allowing a discount of 20% on the marked price, a shopkeeper gains ₹40. If his profit is $11\frac{1}{9}$%, then the value of x is:

Ans
✗ 1. 450
✗ 2. 400
✓ 3. 500
✗ 4. 360

Question ID : **2390873890**
Status : **Answered**
Chosen Option : **3**

Q.14 A, B, and C can do a piece of work in 36 days, 54 days and 108 days, respectively. They started the work together but A left 9 days after the start of the work and B left 3 days before the work was completed. For how many days did C work?

Ans
✓ 1. 29

Download More Papers From GovtJobsAlert.In

Download More Papers From GovtJobsAlert.In

2. 33
3. 30
4. 31

Question ID : **2390873900**
Status : **Not Answered**
Chosen Option : **--**

Q.15 A person divided a certain sum among his three sons in the ratio 2 : 3 : 8. If he had instead divided it in the ratio $\frac{1}{2}:\frac{1}{3}:\frac{1}{8}$, the son who got the least share would have received ₹2200 more. The sum (in ₹) was:

Ans
1. 5940
2. 6556
3. 5980 ✔
4. 6578

Question ID : **2390873895**
Status : **Not Answered**
Chosen Option : **--**

Q.16 A certain sum is lent at x% p.a. simple interest for $\frac{x}{3}$ years. The simple interest on the sum is equal to one-third of the sum. The value of x is:

Ans
1. 6
2. 12
3. 9
4. 10 ✔

Question ID : **2390873898**
Status : **Answered**
Chosen Option : **4**

Q.17 The total surface area of a solid cylinder is 1155 cm^2. Its curved surface area is two-fifth of its total surface area. What is the height (in cm) of the cylinder?

(Take $\pi = \frac{22}{7}$)

Ans
1. 6
2. 5
3. 7 ✔
4. 10.5

Question ID : **2390873905**
Status : **Answered**
Chosen Option : **3**

Q.18 When 5, 6, 8, 9 and 12 divide the least number x, the remainder each case is 1, but x is divisible by 13. What will be the remainder when x is divided by 31?

Ans
1. 1
2. 0
3. 5 ✔
4. 3

Download More Papers From GovtJobsAlert.In

Download More Papers From GovtJobsAlert.In

Question ID : **2390873885**
Status : **Not Answered**
Chosen Option : **--**

Q.19 The following table presents the number of units of a product produced and sold by a company during six years.

Years	No. of units (in thousands)	
	Produced	Sold
2012	320	220
2013	338	328
2014	432	380
2015	256	242
2016	504	470
2017	680	630

What is the ratio of the total number of units of the product sold in 2013 and 2015 to that produced in 2015 and 2016?

Ans
✔ 1. 3 : 4
✘ 2. 7 : 9
✘ 3. 29 : 38
✘ 4. 14 : 19

Question ID : **2390873907**
Status : **Answered**
Chosen Option : **1**

Q.20 The following table presents the number of units of a product produced and sold by a company during six years.

Years	No. of units (in thousands)	
	Produced	Sold
2012	320	220
2013	338	328
2014	432	380
2015	256	242
2016	504	470
2017	680	630

The number of units of the product sold in 2016 is approximately what percent more than the average production of the units in 2012 to 2016?

Ans
✘ 1. 24
✘ 2. 32
✔ 3. 27
✘ 4. 21

Question ID : **2390873908**
Status : **Answered**
Chosen Option : **3**

Q.21 Twice the speed of A is equal to thrice the speed of B. To travel a certain distance, A takes 42 minutes less than B to travel the same distance. What is the time (in minutes) taken by B to travel the same distance?

Ans
✔ 1. 126
✘ 2. 135
✘ 3. 120
✘ 4. 96

Question ID : **2390873902**
Status : **Answered**
Chosen Option : **1**

Download More Papers From GovtJobsAlert.In

Download More Papers From GovtJobsAlert.In

Q.22 The length of a rectangle is 6 cm more than its breadth and its perimeter is 100 cm. If the area of the rectangle is very nearly equal to the area of a circle, then what is the circumference of the circle?

(Take $\pi = \frac{22}{7}$)

Ans
1. 132 cm
2. 66 cm
3. 88 cm ✔
4. 110 cm

Question ID : **2390873904**
Status : **Answered**
Chosen Option : **3**

Q.23 If $(2x - y):(5x + 3y) = 3 : 8$, then $(x^2 + y^2):(x^2 - y^2) =$

Ans
1. 145 : 144 ✔
2. 144 : 143
3. 133 : 122
4. 257 : 255

Question ID : **2390873896**
Status : **Not Answered**
Chosen Option : **--**

Q.24 A trader presently earns 17% profit by selling an article. If he increases the price of the article by ₹33.60, his gain percent increases to 29%. What is the cost price of article?

Ans
1. ₹240
2. ₹300
3. ₹280 ✔
4. ₹320

Question ID : **2390873894**
Status : **Answered**
Chosen Option : **3**

Q.25 Out of 90 students in a class, 60% are girls and rest are boys. The average score in English of boys is 30% more than that of girls. If the average score in English of all the students is 56, then what is the same for the girls?

Ans
1. 65
2. 48
3. 62
4. 50 ✔

Question ID : **2390873889**
Status : **Not Answered**
Chosen Option : **--**

Section : **General awareness**

Q.1 When was the first Home Rule League started by Bal Gangadhar Tilak?

Ans
1. 1912

Download More Papers From GovtJobsAlert.In

Download More Papers From GovtJobsAlert.In

✔ 2. 1916

✘ 3. 1920

✘ 4. 1922

Question ID : **2390874317**
Status : **Not Answered**
Chosen Option : **--**

Q.2 Captain Hawkins and Sir Thomas Roe visited India during the reign of _____.

Ans

✘ 1. Humayun

✔ 2. Jahangir

✘ 3. Akbar

✘ 4. Babur

Question ID : **2390874316**
Status : **Answered**
Chosen Option : **2**

Q.3 Nirmala Sitharaman announced that National Sports Education Board for development of sportspersons to be set up under _____ while presenting the Budget of 2019.

Ans

✘ 1. Khelo aur Badho

✘ 2. Khel India Khel

✔ 3. Khelo India

✘ 4. Khelo aur Padho

Question ID : **2390874303**
Status : **Answered**
Chosen Option : **3**

Q.4 The Noida-based grocery delivery platform 'Veggie India' has been acquired by another grocery delivery firm. Name the acquiring firm.

Ans

✘ 1. Big Basket

✘ 2. Godrej Nature's Basket

✔ 3. Milkbasket

✘ 4. Grofers

Question ID : **2390874301**
Status : **Answered**
Chosen Option : **4**

Q.5 What is the ancient name of the river Kosi?

Ans

✘ 1. Kanhapenna

✘ 2. Karnali

✘ 3. Kubha

✔ 4. Kausiki

Question ID : **2390874312**
Status : **Answered**
Chosen Option : **4**

GovtJobsAlert.In

Download More Papers From GovtJobsAlert.In

Download More Papers From GovtJobsAlert.In

Q.6 Who built the magnificent cave temples 'Ratha' in Mahabalipuram?

Ans
- ✗ 1. Maharana Pratap Singh
- ✓ 2. Narsimha
- ✗ 3. Akbar
- ✗ 4. Ashoka

Question ID : **2390874294**
Status : **Answered**
Chosen Option : **2**

Q.7 Which among the following is NOT an example of Bryophyta?

Ans
- ✗ 1. Funaria
- ✗ 2. Marchantia
- ✓ 3. Chara
- ✗ 4. Riccia

Question ID : **2390874310**
Status : **Not Answered**
Chosen Option : **--**

Q.8 What is the real name of Sister Nivedita?

Ans
- ✗ 1. Aileen Mathew
- ✓ 2. Margaret Elizabeth Noble
- ✗ 3. Agnes Gonxha Bojaxhiu
- ✗ 4. Madeleine Slade

Question ID : **2390874300**
Status : **Not Answered**
Chosen Option : **--**

Q.9 Which among the following music is NOT associated with Uttar Pradesh?

Ans
- ✗ 1. Rasiya
- ✗ 2. Birha
- ✗ 3. Kajari
- ✓ 4. Tappa

Question ID : **2390874293**
Status : **Not Answered**
Chosen Option : **--**

Q.10 When was the Citizenship Act passed?

Ans
- ✓ 1. 1955
- ✗ 2. 1960
- ✗ 3. 1965
- ✗ 4. 1952

Question ID : **2390874304**
Status : **Answered**

GovtJobsAlert.In

Download More Papers From GovtJobsAlert.In

Download More Papers From GovtJobsAlert.In

Chosen Option : **1**

Q.11 Who is the only Indian Air Force officer to be awarded with Param Vir Chakra?

Ans
- ✗ 1. Karam Singh
- ✗ 2. Somnath Singh
- ✓ 3. Nirmal Jit Singh Sekhon
- ✗ 4. Yogendra Singh Yadav

Question ID : **2390874299**
Status : **Not Answered**
Chosen Option : **--**

Q.12 The mouth of Mollusca contains a file-like rasping organ for feeding which is called _____.

Ans
- ✓ 1. radula
- ✗ 2. chitinous
- ✗ 3. coelomate
- ✗ 4. parapodia

Question ID : **2390874309**
Status : **Not Answered**
Chosen Option : **--**

Q.13 Who received the Sportsman of the Year award in the Laureus World Sports Awards 2019?

Ans
- ✗ 1. Tiger Woods
- ✗ 2. Naomi Osaka
- ✓ 3. Novak Djokovic
- ✗ 4. Chloe Kim

Question ID : **2390874297**
Status : **Not Answered**
Chosen Option : **--**

Q.14 Which among the following is NOT a characteristic of Physisorption?

Ans
- ✗ 1. It usually takes place at a low temperature.
- ✓ 2. It is irreversible.
- ✗ 3. It does not require any activation energy.
- ✗ 4. It forms multi-molecular layers.

Question ID : **2390874308**
Status : **Not Answered**
Chosen Option : **--**

Q.15 Laterite soil is rich in Iron and _____.

Ans
- ✓ 1. Aluminium
- ✗ 2. Nitrogen
- ✗ 3. Lime
- ✗ 4. Potassium

GovtJobsAlert.In

Download More Papers From GovtJobsAlert.In

Download More Papers From GovtJobsAlert.In

Question ID : **2390874314**
Status : **Answered**
Chosen Option : **2**

Q.16 'Unbreakable' is the autobiography of _____.

Ans
✔ 1. Mary Kom
✘ 2. Chris Gayle
✘ 3. Wasim Akram
✘ 4. Sania Mirza

Question ID : **2390874298**
Status : **Answered**
Chosen Option : **1**

Q.17 The financial resources of an economy cannot be mobilised by _____.

Ans
✔ 1. Inflation
✘ 2. Taxation
✘ 3. Public Savings
✘ 4. Private Savings

Question ID : **2390874302**
Status : **Not Answered**
Chosen Option : **--**

Q.18 Which among the following is Sri Lanka's highest peak?

Ans
✘ 1. Ritigala
✔ 2. Pidurutalagala
✘ 3. Namunukula
✘ 4. Mihinthale

Question ID : **2390874313**
Status : **Answered**
Chosen Option : **4**

Q.19 In which of the following dance forms women imitate parrots as part of the performance?

Ans
✘ 1. Bhagoria
✔ 2. Suwa
✘ 3. Jawara
✘ 4. Tertali

Question ID : **2390874295**
Status : **Not Answered**
Chosen Option : **--**

Q.20 Which amendment made the provision for free and compulsory education between 6 to 14 years of age?

Ans
✘ 1. 91st
✘ 2. 52nd
✔ 3. 86th

GovtJobsAlert.In

Download More Papers From GovtJobsAlert.In

Download More Papers From GovtJobsAlert.In

✗ 4. 74th

Question ID : **2390874306**
Status : **Not Answered**
Chosen Option : **--**

Q.21 A Golden Slam is winning _____ Grand Slam tournaments as well as the Olympics Gold Medal.

Ans
✓ 1. four
✗ 2. five
✗ 3. two
✗ 4. three

Question ID : **2390874296**
Status : **Not Answered**
Chosen Option : **--**

Q.22 When was the Environment Protection Act passed?

Ans
✗ 1. 1982
✗ 2. 1972
✓ 3. 1986
✗ 4. 1992

Question ID : **2390874311**
Status : **Not Answered**
Chosen Option : **--**

Q.23 How many articles were there in the original Constitution of India?

Ans
✗ 1. 310
✗ 2. 440
✗ 3. 442
✓ 4. 395

Question ID : **2390874305**
Status : **Not Answered**
Chosen Option : **--**

Q.24 _____ is considered as the oldest discovered Indus Valley Civilization site.

Ans
✗ 1. Mohenjo-daro
✓ 2. Bhirrana
✗ 3. Allahdino
✗ 4. Rakhigarhi

Question ID : **2390874315**
Status : **Answered**
Chosen Option : **1**

Q.25 Car moving on a straight road is an example of _____ motion.

Ans
✓ 1. rectilinear

GovtJobsAlert.In

Download More Papers From GovtJobsAlert.In

Download More Papers From GovtJobsAlert.In

2. periodic

3. curvilinear

4. random

Question ID : **2390874307**
Status : **Answered**
Chosen Option : **2**

Download More Papers From GovtJobsAlert.In