Download More Papers From www.GovtJobsAlert.In

Staff Selection Commission
(Government Of India)

QID : 101 - Select the related word from the given alternatives.

Plane : Pilot :: Ship : ?

दिए गए विकल्पों में से संबंधित शब्द को चुनिए।

विमान : पायलट :: जहाज : ?
Options:
1) Captain
कप्तान
2) Soldier
फौजी
3) Navy
नौसेना
4) Major
मेजर
Correct Answer: Captain
कप्तान
Candidate Answer: Navy
नौसेना

QID : 102 - Select the related letters from the given alternatives.

DFI : ACF :: OQT : ?

दिए गए विकल्पों में से संबंधित अक्षरों को चुनिए।

DFI : ACF :: OQT : ?
Options:
1) LNQ

2) MNO

3) MOR

4) HJL
Correct Answer: LNQ
Candidate Answer: LNQ

QID : 103 - Select the related number from the given alternatives.

77 : 84 :: 121 : ?

दिए गए विकल्पों में से संबंधित संख्या को चुनिए।

77 : 84 :: 121 : ?
Options:
1) 132

2) 144

3) 88

4) 212
Correct Answer: 132
Candidate Answer: 132

QID : 104 - Select the odd word from the given alternatives.

दिए गए विकल्पों में से विषम शब्द को चुनिए।

GovtJobsAlert.In

Download More Papers From www.GovtJobsAlert.In

Download More Papers From www.GovtJobsAlert.In

Options:
1) Hills
पहाड़
2) Valleys
घाटी
3) Trees
पेड़
4) Mountains
पर्वत
Correct Answer: Trees
पेड़
Candidate Answer: Trees
पेड़

QID : 105 - Select the odd letters from the given alternatives.

दिए गए विकल्पों में से विषम अक्षरों को चुनिए।
Options:
1) IKM

2) OQS

3) GEC

4) UWY
Correct Answer: GEC
Candidate Answer: GEC

QID : 106 - Select the odd number from the given alternatives.

दिए गए विकल्पों में से विषम संख्या को चुनिए।
Options:
1) 341

2) 342

3) 810

4) 405
Correct Answer: 341
Candidate Answer: 341

QID : 107 - A series is given, with one word missing. Choose the correct alternative from the given ones that will complete the series.

nephew, anther, tenses, prunes, preens, ?

एक अनुक्रम दिया गया है, जिसमें एक शब्द लुप्त है। दिए गए विकल्पों में से वह सही विकल्प चुनिए जो अनुक्रम को पूरा करे।

nephew, anther, tenses, prunes, preens, ?
Options:
1) teen

2) pester

3) repent

4) return
Correct Answer: return
Candidate Answer: pester

QID : 108 - A series is given, with one term missing. Choose the correct alternative from the given ones that will complete the series.

K, J, L, I, M, ?

एक अनुक्रम दिया गया है, जिसमें एक पद लुप्त है। दिए गए विकल्पों में से वह सही विकल्प चुनिए जो अनुक्रम को पूरा करे।

K, J, L, I, M, ?
Options:
1) G

2) H

3) F

4) N
Correct Answer: H
Candidate Answer: H

GovtJobsAlert.In

Download More Papers From www.GovtJobsAlert.In

Download More Papers From www.GovtJobsAlert.In

QID : 109 - A series is given, with one number missing. Choose the correct alternative from the given ones that will complete the series.

-4, ? , 1, 3.5, 6, 8.5

एक अनुक्रम दिया गया है, जिसमें एक संख्या लुप्त है। दिए गए विकल्पों में से वह सही विकल्प चुनिए जो अनुक्रम को पूरा करे।

-4, ? , 1, 3.5, 6, 8.5
Options:
1) 2

2) 1.5

3) -1.5

4) -2
Correct Answer: -1.5
Candidate Answer: -1.5

QID : 110 - Aarav's birthday is on Sunday, 12th March . On what day of the week will be Madhup's Birthday in the same year if Madhup was born on 10th August?

आरव का जन्मदिन रविवार 12 मार्च को है। यदि मधुप का जन्म 10 अगस्त को हुआ था तो उसी वर्ष मधुप का जन्मदिन सप्ताह में किस दिन होगा?
Options:
1) Thursday
गुरूवार
2) Wednesday
बुधवार
3) Friday
शुक्रवार
4) Saturday
शनिवार
Correct Answer: Thursday
गुरूवार
Candidate Answer: Wednesday
बुधवार

QID : 111 - The weights of 4 boxes are 20, 30, 50 and 70 kilograms. Which of the following cannot be the total weight, in kilograms, of any combination of these boxes and in a combination a box can be used only once?

चार बक्सों का वजन 20, 30, 50 और 70 किलोग्राम है। निम्नलिखित में से बक्सों के किसी भी संयोजन से कुल वज़न, किलोग्राम में कौन सा नहीं हो सकता है और एक संयोजन में एक बक्सा एक ही बार प्रयोग में लाया जा सकता है?
Options:
1) 170
2) 160
3) 120
4) 150
Correct Answer: 160
Candidate Answer: 170

QID : 112 - From the given words, select the word which cannot be formed using the letters of the given word.

FAMISHED

निम्नलिखित विकल्पों में से वह शब्द चुनिए जो दिए गए शब्द के अक्षरों का प्रयोग करके नहीं बनाया जा सकता:

FAMISHED
Options:
1) SHADE

2) MEDIAS

3) MASHED

4) AMUSED
Correct Answer: AMUSED
Candidate Answer: AMUSED

QID : 113 - If **ENCRYPT** is coded as **VMXIBKG,** then how will **ARC** be coded as?

यदि **ENCRYPT** को किसी कोड में **VMXIBKG** लिखा जाता है, तो **ARC** को उसी कोड में क्या लिखा जाएगा?

GovtJobsAlert.In

Download More Papers From www.GovtJobsAlert.In

Download More Papers From www.GovtJobsAlert.In

Options:
1) PQE

2) ZIX

3) ZSX

4) QTB
Correct Answer: ZIX
Candidate Answer: ZIX

QID : 114 - In a certain code language, '+' represents 'x', '-' represents '+', 'x' represents '÷' and '÷' represents '-'. What is the answer to the following question?

550 x 22 - 24 + 3 = ?

किसी कोड भाषा में, '+' का मतलब 'x' है, '-' का मतलब '+' है, 'x' का मतलब '÷' है और '÷' का मतलब '-' है। निम्नलिखित प्रश्न का उत्तर क्या है?

550 x 22 - 24 + 3 = ?
Options:
1) 91

2) 97

3) 77

4) 68
Correct Answer: 97
Candidate Answer: 97

QID : 115 - If **9@7=4**; **6@1=10**; **7@4=6**; then what is the value of **8@2=?**

यदि **9@7=4**; **6@1=10**; **7@4=6**; तो **8@2 = ?** का मान ज्ञात कीजिये।
Options:
1) 1
2) 35
3) 26
4) 12
Correct Answer: 12
Candidate Answer: [NOT ANSWERED]

QID : 116 -

Select the missing number from the given responses

दिए गए विकल्पों में से लुप्त संख्या चुनिए।

?	105	96
13	15	12
5	7	8

Options:
1) 9

2) 201

3) 65

4) 101
Correct Answer: 65
Candidate Answer: 65

GovtJobsAlert.In

Download More Papers From www.GovtJobsAlert.In

Download More Papers From www.GovtJobsAlert.In

QID : 117 - A man walks 3 km West, then turns South and walks 7 km, then turns East and walks 3 km, then turns to his right and walks 5 km. Where is he now with reference to her starting position?

एक व्यक्ति 3 कि.मी. पश्चिम की ओर चलता है, फिर दक्षिण की ओर मुड़ जाता है और 7 कि.मी. तक चलता है, फिर पूर्व की ओर मुड़ जाता है, और 3 कि.मी. तक चलता है, फिर अपनी दाईं ओर मुड़ जाता है और 5 कि.मी. तक चलता है। वह अपनी प्रारंभिक स्थिति से अब कहां हैं?

Options:
1) 12 km North
12 कि.मी. उत्तर
2) 2 km South
2 कि.मी. दक्षिण
3) 12 km South
12 कि.मी. दक्षिण
4) 2 km North
2 कि.मी. उत्तर

Correct Answer: 12 km South
12 कि.मी. दक्षिण

Candidate Answer: 12 km South
12 कि.मी. दक्षिण

QID : 118 - In the question two statements are given, followed by two conclusions, I and II. You have to consider the statements to be true even if it seems to be at variance from commonly known facts. You have to decide which of the given conclusions, if any, follows from the given statements.

Statement 1 : Some books are diaries.
Statement 2 : All books are paper.

Conclusion I : All diaries are paper.
Conclusion II : Some paper are diaries.

प्रश्न में दो कथन दिये गये हैं जिसके आगे दो निष्कर्ष I और II निकाले गये हैं। आपको मानना है कि दोनो कथन सत्य है चाहे वह सामान्यत: ज्ञात तथ्यों से भिन्न प्रतीत होते हों। आपको निर्णय करना है की दिए गए निष्कर्षों में से कौन-सा/कौन-से निश्चित रूप से कथन द्वारा सही निकाला जा सकता है/सकते हैं, यदि कोई हो।

कथन 1 : कुछ पुस्तकें डायरी हैं।
कथन 2 : सभी पुस्तकें कागज हैं।

निष्कर्ष I : सभी डायरी कागज हैं।
निष्कर्ष II : कुछ कागज डायरी हैं।

Options:
1) Only conclusion I follows
केवल निष्कर्ष I सही है
2) Only conclusion II follows
केवल निष्कर्ष II सही है
3) Both I and II follow
दोनों निष्कर्ष I और II सही है
4) Neither I nor II follows
ना तो निष्कर्ष I सही है ना ही निष्कर्ष II

Correct Answer: Only conclusion II follows
केवल निष्कर्ष II सही है

Candidate Answer: Only conclusion I follows
केवल निष्कर्ष I सही है

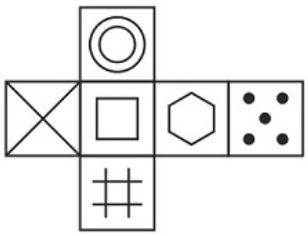

QID : 119 -

Which of the following cube in the answer figure cannot be made based on the unfolded cube in the question figure?

निम्नलिखित उत्तर आकृति में से कौन सा घन दिए गए प्रश्न आकृति में से खुले घन से बनाया नहीं जा सकता?

Download More Papers From www.GovtJobsAlert.In

Download More Papers From www.GovtJobsAlert.In

Options:
1)
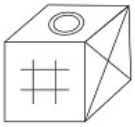

2)
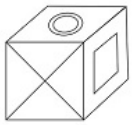

3)
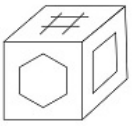

4)
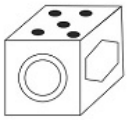

Correct Answer:
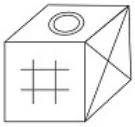

Candidate Answer:
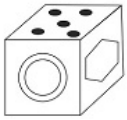

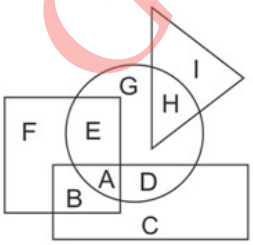

QID : 120 -

In the following figure, square represents Professors, triangle represents Social Workers, circle represents Dieticians and rectangle represents Men. Which set of letters represents Dieticians who are not men?

निम्नलिखित आकृति में, वर्ग प्रोफेसरों को दर्शाता है, त्रिभुज सामाजिक कार्यकर्ताओं को दर्शाता है, वृत्त आहार विशेषज्ञों को दर्शाता है और आयत पुरुषों को दर्शाता है। अक्षरों का कौन सा समूह आहार विशेषज्ञों को दर्शाता है जो पुरुष नहीं हैं?

Options:
1) A,D
2) B,C
3) E, G,H
4) A,B,C,D,E,G,H
Correct Answer: E, G,H
Candidate Answer: E, G,H

GovtJobsAlert.In

Download More Papers From www.GovtJobsAlert.In

Download More Papers From www.GovtJobsAlert.In

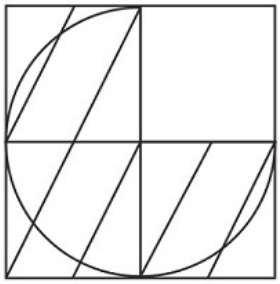

QID : 121 -

Which answer figure will complete the pattern in the question figure?

निम्नलिखित में से कौन-सी उत्तर आकृति प्रश्न आकृति के प्रतिरूप को पूरा करेगी?

Options:

1)

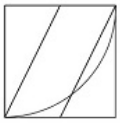

2)

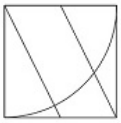

3)

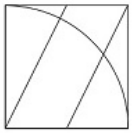

4)

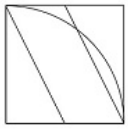

Correct Answer:

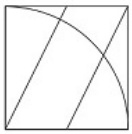

Candidate Answer:

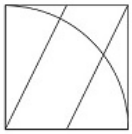

GovtJobsAlert.In

Download More Papers From www.GovtJobsAlert.In

Download More Papers From www.GovtJobsAlert.In

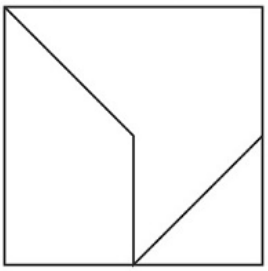

QID : 122 -

From the given answer figures, select the one in which the question figure is hidden/embedded.

दी गई उत्तर आकृतियों में से उस आकृति को चुनिए जिसमें प्रश्न आकृति निहित है|

Options:

1)

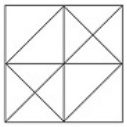

2)

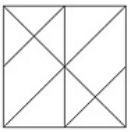

3)

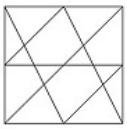

4)

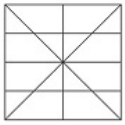

Correct Answer:

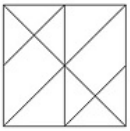

Candidate Answer:

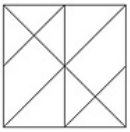

GovtJobsAlert.In

Download More Papers From www.GovtJobsAlert.In

Download More Papers From www.GovtJobsAlert.In

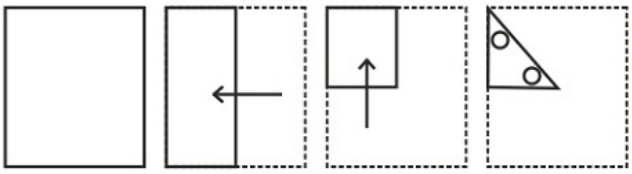

QID : 123 -

A piece of paper is folded and punched as shown below in the question figures. From the given answer figures, indicate how it will appear when opened.

प्रश्न आकृतियों में दिखाए अनुसार कागज को मोड़कर उसमें छेद करने तथा खोलने के बाद वह किस उत्तर आकृति जैसा दिखाई देगा?

Options:

1)

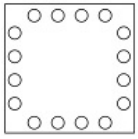

2)

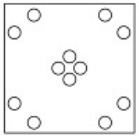

3)

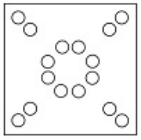

4)

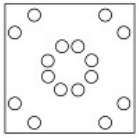

Correct Answer:

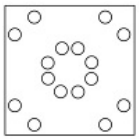

Candidate Answer:

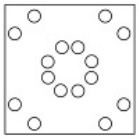

GovtJobsAlert.In

Download More Papers From www.GovtJobsAlert.In

Download More Papers From www.GovtJobsAlert.In

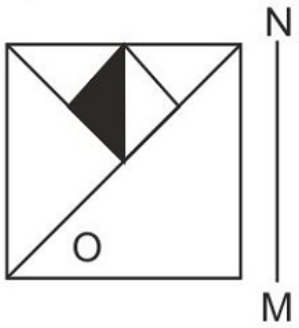

QID : 124 -

If a mirror is placed on the line MN, then which of the answer figures is the right image of the given figure?

यदि एक दर्पण को MN रेखा पर रखा जाए तो दी गई उत्तर आकृतियों में से कौन-सी आकृति प्रश्न आकृति का सही प्रतिबिम्ब होगी?

Options:

1)

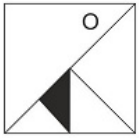

2)

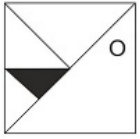

3)

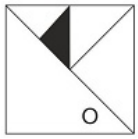

4)

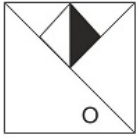

Correct Answer:

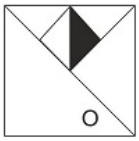

Candidate Answer:

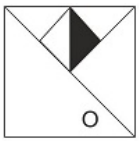

GovtJobsAlert.In

Download More Papers From www.GovtJobsAlert.In

Download More Papers From www.GovtJobsAlert.In

QID : 125 -

A word is represented by only one set of numbers as given in any one of the alternatives. The sets of numbers given in the alternatives are represented by two classes of alphabets as shown in the given two matrices. The columns and rows of Matrix-I are numbered from 0 to 4 and that of Matrix-II are numbered from 5 to 9. A letter from these matrices can be represented first by its row and next by its column, for example 'K' can be represented by 30, 41 etc and 'Z' can be represented by 77, 68 etc. Similarly, you have to identify the set for the word 'NEST'.

एक शब्द केवल एक संख्या-समूह द्वारा दर्शाया गया है, जैसा कि विकल्पों में से किसी एक में दिया गया है। विकल्पों में दिए गए संख्या-समूह अक्षरों के दो वर्गों द्वारा दर्शाए गए हैं, जैसा कि दिए गए दो आव्यूहों में है। आव्यूह-I के स्तम्भ और पंक्ति की संख्या 0 से 4 और आव्यूह-II की 5 से 9 है। इन आव्यूहों से एक अक्षर को पहले उसकी पंक्ति और बाद में स्तम्भ संख्या द्वारा दर्शाया जा सकता है। उदहारण के लिए 'K' को 30, 41 आदि द्वारा दर्शाया जा सकता है तथा 'Z' को 77, 68 आदि द्वारा दर्शाया जा सकता है। इसी तरह से आपको प्रश्न में दिए शब्द 'NEST' के लिए समूह को पहचानना है।

Matrix I
आव्यूह - I

	0	1	2	3	4
0	D	K	D	A	K
1	I	C	E	F	D
2	H	M	G	M	F
3	K	C	G	C	B
4	G	K	A	A	J

Matrix II
आव्यूह - II

	5	6	7	8	9
5	S	U	S	Y	X
6	O	P	N	Z	Q
7	S	T	Z	T	S
8	W	R	Y	R	W
9	R	R	O	U	R

Options:
1) 67,12,75,78

2) 12,14,58,75

3) 44,41,55,78

4) 44,31,79,76
Correct Answer: 67,12,75,78
Candidate Answer: 67,12,75,78

QID : 126 - A commodity market has a _____ structure, if there is one seller of the commodity, the commodity has no substitute, and entry into the industry by another firm is prevented.

यदि वस्तु का एल ही विक्रेता हो, वस्तु का कोई स्थानापन्न नहीं हो तथा उद्योग में अन्य फर्मों का प्रवेश वर्जित हो तो उस वस्तु बाज़ार की सरंचना _____ कहलाता है।
Options:
1) Perfect Competition
पूर्ण प्रतिस्पर्धा
2) Monopoly
एकाधिकार
3) Oligopoly
अल्पाधिकार
4) Monopolistic Competition
एकाधिकार प्रतिस्पर्धा
Correct Answer: Monopoly
एकाधिकार
Candidate Answer: Monopoly
एकाधिकार

QID : 127 - The short run average cost curve is ____ shaped.

अल्पकालीन औसत लागत वक्र _____ आकर के होते हैं।
Options:
1) U

2) V

3) X

4) W
Correct Answer: U

GovtJobsAlert.In

Download More Papers From www.GovtJobsAlert.In

Download More Papers From www.GovtJobsAlert.In

Candidate Answer: V

QID : 128 - "Foreign jurisdiction" is listed in the _____ list given in the Seventh Schedule in the Constitution of India.

"विदेशी अधिकार क्षेत्र" भारत के संविधान की सातवीं अनुसूची में दी गयी ____ सूची में सूचीबद्ध है।

Options:
1) Union
केंद्रीय
2) State
राज्य
3) Global
विश्व
4) Concurrent
समवर्ती

Correct Answer: Union
केंद्रीय

Candidate Answer: Union
केंद्रीय

QID : 129 - Which Fundamental Right in the Indian Constitution includes abolition of untouchability?

भारतीय संविधान के किस मौलिक अधिकार के अंतर्गत छुआछूत की समाप्ति शामिल है?

Options:
1) Right to Liberty and Personal Freedom
स्वतंत्रता का अधिकार एवं व्यक्तिगत स्वतंत्रता
2) Right to Freedom of Religion
धार्मिक स्वतंत्रता का अधिकार
3) Right to Equality
समानता का अधिकार
4) Cultural and Educational Rights
सांस्कृतिक और शैक्षणिक अधिकार

Correct Answer: Right to Equality
समानता का अधिकार

Candidate Answer: Right to Equality
समानता का अधिकार

QID : 130 - _____, succeeded to the throne of Ferghana in 1494 when he was only 12 years old.

_____ ने जब 1494 में फरघाना राज्य का उत्तराधिकार प्राप्त किया तब उसकी उम्र केवल 12 वर्ष की थी।

Options:
1) Humayun
हुमायूं
2) Akbar
अकबर
3) Jahangir
जहांगीर
4) Babur
बाबर

Correct Answer: Babur
बाबर

Candidate Answer: Akbar
अकबर

QID : 131 - Name the British General who was responsible for the Jallianwalla Bagh massacre.

उस ब्रिटिश जनरल का नाम बताएं जो जलियांवाला बाग़ हत्याकांड के लिए ज़िम्मेदार था।

Options:
1) Hastings
हेस्टिंग्स
2) Cornwallis
कॉर्नवालिस
3) Dyer
डायर
4) Dalhousie
डलहौज़ी

Correct Answer: Dyer
डायर

Candidate Answer: Dyer
डायर

QID : 132 - _____ influences the rate of weathering and humus in soil formation.

मृदा निर्माण में _____ अपक्षय और ह्यूमस निर्माण की दर को प्रभावित करते हैं।

Download More Papers From www.GovtJobsAlert.In

Download More Papers From www.GovtJobsAlert.In

Options:
1) Flora & Fauna
वनस्पतिजात और प्राणिजात
2) Time
समय
3) Parent rock
जनक चट्टान
4) Climate
जलवायु

Correct Answer: Climate
जलवायु

Candidate Answer: Parent rock
जनक चट्टान

QID : 133 - The longitudes of main land of India extends between _____.

भारत की मुख्य भूमि का देशांतर _____ के बीच फैला हुआ है।

Options:
1) 68°7' E and 97°25' E
68°7' पूर्व और 97°25' पूर्व
2) 68°7' W and 97°25' W
68°7' पश्चिम और 97°25' पश्चिम
3) 68°7' N and 97°25' N
68°7' उत्तर और 97°25' उत्तर
4) 68°7' S and 97°25' S
68°7' दक्षिण और 97°25' दक्षिण

Correct Answer: 68°7' E and 97°25' E
68°7' पूर्व और 97°25' पूर्व

Candidate Answer: 68°7' E and 97°25' E
68°7' पूर्व और 97°25' पूर्व

QID : 134 - A healthy adult man has, on an average, _____ (in millions) of RBCs mm^{-3} of blood.

एक स्वस्थ वयस्क व्यक्ति में, लगभग _____ (मिलियन मि.मी$^{-3}$ में) रक्त होती है।

Options:
1) 5 - 5.5
2) 4 - 4.5
3) 3 - 3.5
4) 6 - 6.5

Correct Answer: 5 - 5.5

Candidate Answer: 6 - 6.5

QID : 135 - The female sex organs in a flower is the _____.

पुष्प में मादा लैंगिक अंग _____ हैं।

Options:
1) Zoospores
जूस्पोर
2) stamen
पुंकेसर
3) pistil
स्त्रीकेसर
4) Chlorophyceae
क्लोरोफाइसी

Correct Answer: pistil
स्त्रीकेसर

Candidate Answer: stamen
पुंकेसर

QID : 136 - Animals in which the cells are arranged in two embryonic layers are called _____.

जिन प्राणियों में कोशिकाएं दो भ्रूणीय स्तरों में व्यवस्थित होती हैं, उन्हें _____ कहते हैं।

Options:
1) Diploblastic
द्विकोरिक
2) Extoderm
बाह्य त्वचा
3) Tripoblastic
त्रिकोरकी
4) Endoderm
अंत: त्वचा

Correct Answer: Diploblastic
द्विकोरिक

Candidate Answer: Diploblastic
द्विकोरिक

GovtJobsAlert.In

Download More Papers From www.GovtJobsAlert.In

Download More Papers From www.GovtJobsAlert.In

QID : 137 - An image formed by a plane mirror, that cannot be obtained on a screen is called _____.

समतल दर्पण द्वारा बनने वाले जिस प्रतिबिंब को परदे पर प्राप्त नहीं किया जा सकता, उसे क्या कहते हैं?

Options:
1) Virtual image
आभासी प्रतिबिंब
2) Real image
वास्तविक प्रतिबिंब
3) Inverted image
उल्टा प्रतिबिंब
4) Erect image
सीधा प्रतिबिंब

Correct Answer: Virtual image
आभासी प्रतिबिंब

Candidate Answer: Inverted image
उल्टा प्रतिबिंब

QID : 138 - The force exerted by a magnet is an example of _____.

चुंबक द्वारा लगाया गया बल _____ का एक उदाहरण है।

Options:
1) Non-contact force
असंपर्क बल
2) Muscular force
पेशीय बल
3) Contact force
संपर्क बल
4) Electrostatic force
स्थिर वैद्युत बल

Correct Answer: Non-contact force
असंपर्क बल

Candidate Answer: Contact force
संपर्क बल

QID : 139 - A _____ is a collection of letters, digits, punctuation characters, and so on.

_____ शब्दों, अंकों, विराम-चिन्हों इत्यादि का संग्रह है।

Options:
1) Numbers
संख्या
2) String
स्ट्रिंग
3) Arrays
विन्यास
4) Boolean Values
बूलियन मान

Correct Answer: String
स्ट्रिंग

Candidate Answer: Arrays
विन्यास

QID : 140 - A change in which a substance undergoes a change in its physical properties is called _____.

वह परिवर्तन जिसमें किसी पदार्थ के भौतिक गुणों में परिवर्तन हो जाता है, _____ कहलाता है।

Options:
1) Chemical Properties
रासायनिक गुण
2) Physical Properties
भौतिक गुण
3) Chemical Change
रासायनिक परिवर्तन
4) Physical Change
भौतिक परिवर्तन

Correct Answer: Physical Change
भौतिक परिवर्तन

Candidate Answer: Physical Change
भौतिक परिवर्तन

QID : 141 - The process of depositing a layer of zinc on iron is called _____ .

लोहे पर जिंक की परत चढाने का प्रक्रम को क्या कहते हैं?

GovtJobsAlert.In

Download More Papers From www.GovtJobsAlert.In

Download More Papers From www.GovtJobsAlert.In

Options:
1) Galvanisation
यशद लेपन (गैल्वेनाइजेशन)
2) Crystallisation
क्रिस्टलीकरण
3) Rusting
जंग लगना
4) Baking
बेकिंग

Correct Answer: Galvanisation
यशद लेपन (गैल्वेनाइजेशन)

Candidate Answer: Galvanisation
यशद लेपन (गैल्वेनाइजेशन)

QID : 142 - _____ is the most ecologically relevant environmental factor.

____ पारिस्थितिक रूप से सबसे ज़्यादा प्रासंगिक पर्यावरणीय कारक है।

Options:
1) Water
जल
2) Temperature
तापमान
3) Light
प्रकाश
4) Soil
मृदा

Correct Answer: Temperature
तापमान

Candidate Answer: Water
जल

QID : 143 - _____ project is an ambitious Union Government Project which integrates the efforts to clean and protect the Ganga river in a comprehensive manner.

____ परियोजना केंद्र सरकार की एक महत्वाकांक्षी परियोजना है जिसका उद्देश्य गंगा नदी को स्वच्छ और सुरक्षित रखने के प्रयासों को विस्तारयुक्त तरीके से एकीकृत करना है।

Options:
1) Uday Desh Ka Aam Nagrik
उदय देश का आम नागरिक
2) Urja Ganga
उर्जा गंगा
3) Ek Bharat Shrestha Bharat
एक भारत श्रेष्ठ भारत
4) Namami Ganga Yojana
नमामि गंगा योजना

Correct Answer: Namami Ganga Yojana
नमामि गंगा योजना

Candidate Answer: Namami Ganga Yojana
नमामि गंगा योजना

QID : 144 - Who discovered Antarctica?

अंटार्कटिका की खोज किसने की थी?

Options:
1) James Cook
जेम्स कुक
2) Friedrich Miescher
फ्रेडरिक मिशर
3) George Crum
जॉर्ज क्रम
4) Christopher Columbus
क्रिस्टोफ़र कोलम्बस

Correct Answer: James Cook
जेम्स कुक

Candidate Answer: James Cook
जेम्स कुक

QID : 145 - The final of 2014 FIFA Men's World Cup was played between which of the following countries?

2014 के फीफा विश्व कप (पुरुष) का फाइनल मैच निम्नलिखित में से किन देशों के बीच खेला गया था?

GovtJobsAlert.In

Download More Papers From www.GovtJobsAlert.In

Download More Papers From www.GovtJobsAlert.In

Options:
1) France and Argentina
फ्रांस और अर्जेण्टीना
2) Germany and France
जर्मनी और फ्रांस
3) Germany and Argentina
जर्मनी और अर्जेण्टीना
4) Italy and Germany
इटली और जर्मनी

Correct Answer: Germany and Argentina
जर्मनी और अर्जेण्टीना

Candidate Answer: Germany and Argentina
जर्मनी और अर्जेण्टीना

QID : 146 - Bikaner school, Jaipur school, Marwar school, Mewar school are all schools of?

बीकानेर स्कूल, जयपुर स्कूल, मारवाड़ स्कूल, मेवाड़ स्कूल सभी किससे संबंधित हैं?

Options:
1) Miniature paintings
लघु चित्रकला
2) Rajput paintings
राजपूत चित्रकला
3) Madhubani paintings
मधुबनी चित्रकला
4) Cave paintings
गुफा चित्रकला

Correct Answer: Rajput paintings
राजपूत चित्रकला

Candidate Answer: Rajput paintings
राजपूत चित्रकला

QID : 147 - Which film won the award for Best Film at the 61st Filmfare Award held in 2016?

2016 में 61 वें फिल्मफेयर अवॉर्ड में सर्वश्रेष्ठ फिल्म के लिए किस फिल्म ने पुरस्कार जीता था?

Options:
1) Tubelight
ट्यूबलाइट
2) Sultan
सुल्तान
3) Bajirao Mastani
बाजीराव मस्तानी
4) Badlapur
बदलापुर

Correct Answer: Bajirao Mastani
बाजीराव मस्तानी

Candidate Answer: Bajirao Mastani
बाजीराव मस्तानी

QID : 148 - Which of the statements given below are correct?

1. The author of 'My Country My Life' is L.K Advani.
2. 'Wings of Fire' is an Autobiography of Subhash Chandra.
3. The author of 'The Great Indian Novel' is Shashi Tharoor.

निचे दिये गये कथनों में से कौन से कथन सही हैं?

1. 'माय कंट्री माय लाइफ' के लेखक एल. के. अडवाणी हैं।
2. 'विंग्स ऑफ़ फायर' सुभाष चंद्रा की आत्मकथा है।
3. 'द ग्रेट इन्डियन नॉवेल' के लेखक शशि थरूर हैं।

Options:
1) 1 and 2
1 और 2
2) 2 and 3
2 और 3
3) 1 and 3
1 और 3
4) 1, 2 and 3
1, 2 और 3

Correct Answer: 1 and 3
1 और 3

Candidate Answer: 1, 2 and 3
1, 2 और 3

GovtJobsAlert.In

Download More Papers From www.GovtJobsAlert.In

Download More Papers From www.GovtJobsAlert.In

QID : 149 - IMF has predicted that the global economy would grow at _____ % in 2017.

आईएमएफ ने भविष्यवाणी की है कि 2017 में _____ % पर विश्व अर्थव्यवस्था बढ़ेगी।

Options:
1) 5.5

2) 4.5

3) 3.5

4) 2.5
Correct Answer: 3.5
Candidate Answer: 3.5

QID : 150 - Citizen of which neighbouring country does not require a passport or visa to enter India?

किस पड़ोसी देश के नागरिकों के लिए भारत में प्रवेश करने के लिए पासपोर्ट या वीज़ा की आवश्यकता नहीं है?

Options:
1) Pakistan
पाकिस्तान
2) Bangladesh
बांग्लादेश
3) Nepal
नेपाल
4) China
चीन
Correct Answer: Nepal
नेपाल
Candidate Answer: Nepal
नेपाल

QID : 151 - What is the HCF of 6345 and 2160?

6345 और 2160 के महत्तम समापवर्तक क्या है?

Options:
1) 45
2) 135

3) 270
4) 15
Correct Answer: 135

Candidate Answer: 135

QID : 152 - A can do a work in 24 days and B in 40 days. If they work on it together for 10 days, then what fraction of work is left?

A एक काम को 24 दिन में और B 40 दिनों में कर सकते हैं। यदि वे एक साथ मिलकर 10 दिनों तक काम करते हैं, तो काम का कितना अंश बच जाता है?

Options:
1) 1/2
2) 1/3

3) 2/3

4) 3/4
Correct Answer: 1/3

Candidate Answer: 1/2

QID : 153 - What is the circumference (in cm) of a circle whose area is 616 sq cm?

एक वृत्त की परिधि (सें.मी. में) क्या है जिसका क्षेत्रफल 616 वर्ग सें.मी. है?

Options:
1) 44
2) 66

3) 22

4) 88
Correct Answer: 88
Candidate Answer: 88

QID : 154 - If a retailer offers a discount of 20% on the marked price of his goods and thus ends up selling at cost price, what was the % mark up?

अगर कोई खुदरा व्यापारी अपने सामान की अंकित मूल्य पर 20% की छूट देता है और इस तरह लागत मूल्य पर बेचता है, तो लागत मुल्य से अंकित मूल्य कितने प्रतिशत अधिक था?

Download More Papers From www.GovtJobsAlert.In

Download More Papers From www.GovtJobsAlert.In

Options:
1) 20
2) 25

3) 30
4) 40
Correct Answer: 25

Candidate Answer: 25

QID : 155 - In an MBA selection process, the ratio of selected to unselected was 11:2. If 40 less had applied and 20 less selected, the ratio of selected to unselected would have been 10:1. How many candidates had applied for the process?

एमबीए चयन प्रक्रिया में, चुने गए और न चुने गए लोगों का अनुपात 11:2 था। यदि 40 कम लोगों ने आवेदन किया होता और 20 कम चुने गए होते, तो चयनित और न चयनित लोगों का अनुपात 10:1 होता। इस प्रक्रिया के लिए कितने उम्मीदवारों ने आवेदन किया था?

Options:
1) 220
2) 260

3) 300

4) 340
Correct Answer: 260

Candidate Answer: 260

QID : 156 - What is the average of all natural numbers from 21 to 39?

21 से 39 तक की सभी प्राकृतिक संख्याओं की औसत क्या है?

Options:
1) 30
2) 31

3) 29

4) 28
Correct Answer: 30
Candidate Answer: 30

QID : 157 - A farmer buys a goat and a sheep for Rs 3500. He sold the sheep at a profit of 20 percent and the goat at a loss of 10 percent. If he sold both the animals at the same price, then the cost price (in Rs) of the cheaper animal was?

एक किसान 3500 रु में एक बकरी और एक भेड़ खरीदता है। उसने भेड़ को 20 प्रतिशत के लाभ और बकरी को 10 प्रतिशत की हानि पर बेचा। अगर उसने दोनों जानवरों को एक ही कीमत पर बेचा होता, तो सस्ते जानवर की लागत मूल्य क्या (रु में) थी?

Options:
1) 2000
2) 1500

3) 1750
4) 2250
Correct Answer: 1500

Candidate Answer: 2250

QID : 158 - Two numbers are 10% and 20% lesser than a third number respectively. By how much percent is the second number should be enhanced to make it equal to the first number?

दो संख्याएं तीसरी संख्या से क्रमशः 10% और 20% कम हैं। पहली संख्या के बराबर बनाने के लिए दूसरी संख्या को कितने प्रतिशत से बढ़ाया जा सकता है?

Options:
1) 10
2) 15

3) 12.5

4) 8
Correct Answer: 12.5

Candidate Answer: 12.5

QID : 159 - Two cars A and B travel from one city to another, at speeds of 35 km/hr and 45 km/hr respectively. If car B takes 2 hours lesser time than car A for the journey, then the distance (in kms) between the two cities is?

दो कारों A और B यात्रा क्रमशः 35 कि.मी. / घंटा और 45 कि.मी. / घंटा की गति से एक शहर से दूसरे शहर की यात्रा करती हैं। यदि कार B को यात्रा के लिए कार A से 2 घंटे कम समय लगता है, तो दो शहरों के बीच की दूरी (कि.मी. में) कितनी है?

Download More Papers From www.GovtJobsAlert.In

Download More Papers From www.GovtJobsAlert.In

Options:
1) 345
2) 375

3) 415

4) 315
Correct Answer: 315
Candidate Answer: [NOT ANSWERED]

QID : 160 - At what rate of compound interest (in %) per annum will a sum of Rs. 15,000 become Rs. 18,150 in 2 years?

प्रति वर्ष चक्रवृद्धि ब्याज के किस दर (% में) से 2 साल में 15,000 रु की राशि 18,150 रुपये हो जाएगी?
Options:
1) 11
2) 10

3) 9

4) 12
Correct Answer: 10

Candidate Answer: 10

QID : 161 - If 9x - [5(2x + 1)/2] = 9/2, then the value of x is?

यदि 9x - [5(2x + 1)/2] = 9/2, तो x का मान क्या है?
Options:
1) 7/4
2) -7/4

3) 4/7
4) -4/7
Correct Answer: 7/4
Candidate Answer: [NOT ANSWERED]

QID : 162 - If a + b = 4 and ab = -21, then what is the value of $a^3 + b^3$?

यदि a + b = 4 और ab = -21 है, तो $a^3 + b^3$ का मान क्या होगा?
Options:
1) 370
2) 158

3) 185

4) 316
Correct Answer: 316
Candidate Answer: 316

QID : 163 - The sum of a fraction and 10 times its reciprocal is 37/4. What is the fraction?

एक भिन्न और उस भिन्न के व्युत्क्रम के 10 गुना का योग 37/4 है। भिन्न क्या है?
Options:
1) 5/4
2) 4/5

3) 3/4

4) 4/3
Correct Answer: 5/4
Candidate Answer: 3/4

QID : 164 - The 2nd and 6th term of an arithmetic progression are 8 and 20 respectively. What is the 20th term?

एक समांतर श्रेणी का दूसरा और छठा पद क्रमशः 8 और 20 है। 20वां पद क्या होगा?
Options:
1) 56
2) 65

3) 62
4) 59
Correct Answer: 62
Candidate Answer: 56

Download More Papers From www.GovtJobsAlert.In

Download More Papers From www.GovtJobsAlert.In

QID : 165 - What is the reflection of the point (3, 2) in the line y = -2?

रेखा y = -2 में बिंदु (3, 2) का प्रतिबिंब क्या है?

Options:
1) (-7 , 2)
2) (-3 , -6)

3) (-7 , -2)

4) (3 , -6)
Correct Answer: (3 , -6)
Candidate Answer: [NOT ANSWERED]

QID : 166 - What is the distance between the points (3 , 6) and (-2 , -6)?

बिंदू (3, 6) और (-2, -6) के बीच की दूरी कितनी है?

Options:
1) 15
2) 13

3) 11

4) 12
Correct Answer: 13

Candidate Answer: 12

QID : 167 - What is the equation of a line which has 3 as x-intercept and -5 as y-intercept?

एक रेखा के समीकरण का पता लगाएं, जिसका x-प्रतिच्छेद 3 और y-प्रतिच्छेद -5 है?

Options:
1) 3x - 5y = 15
2) 5x - 3y = 15

3) 5x + 3y = 15

4) 3x + 5y = 15
Correct Answer: 5x - 3y = 15

Candidate Answer: [NOT ANSWERED]

QID : 168 - ΔABC is right angled at B. BD is an altitude. DC = 9 cm and AC = 25 cm. What is the value of BC (in cm)?

ΔABC, B पर समकोण है। BD उसकी ऊंचाई है। DC = 9 सें.मी. और AC = 25 सें.मी. है। BC (सें.मी. में) का मान क्या होगा?

Options:
1) 12
2) 18

3) 16

4) 15
Correct Answer: 15
Candidate Answer: 16

QID : 169 - What is the value of Tan 45° - 1/√3 Sec 60°?

Tan 45° - 1/√3 Sec 60° का मान क्या है?

Options:
1) (1 - 2√3)/2
2) (√2 - √3)/√6

3) (3 - 2√3)/3

4) (1 - 2√2)/2
Correct Answer: (3 - 2√3)/3

Candidate Answer: (1 - 2√3)/2

QID : 170 - Δ DEF is right angled at E. If m∠D = 30°, what is the length of DE (in cm), if EF = 6√3 cm?

Δ DEF, E पर समकोण है। यदि m∠D = 30° है, तो DE की लंबाई (सें.मी. में) क्या है, यदि EF = 6√3 सें.मी. है?

Download More Papers From www.GovtJobsAlert.In

Download More Papers From www.GovtJobsAlert.In

Options:
1) 18
2) 12√3

3) 18√3
4) 12
Correct Answer: 18
Candidate Answer: 18

QID : 171 - If Sin θ = 20/29 , then what is the value of Sec Sin θ ?

यदि Sin Sin θ = 20/29, तो Sec Sin θ का मान क्या है?
Options:
1) 29/21
2) 29/20

3) 21/20

4) 21/29
Correct Answer: 29/21
Candidate Answer: 21/29

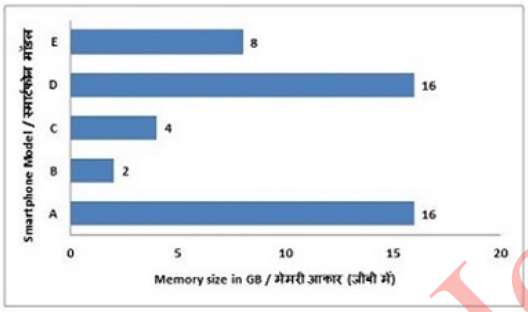

QID : 172 -
The bar graph shows the internal memory size of 5 different smartphone models (A, B, C, D, E). Study the diagram and answer the following questions.

बार ग्राफ 5 भिन्न-भिन्न स्मार्टफोन मॉडलों (A, B, C, D, E) के आंतरिक मेमरी आकार दर्शाता है। इस आरेख का अध्ययन करें और निम्नलिखित प्रश्नों का उत्तर दें।

Which two models have the same memory size?

किन दो मॉडलों का मेमरी आकार समान है?
Options:
1) E and C
E और C
2) B and D
B और D
3) D and A
D और A
4) A and E
A और E
Correct Answer: D and A
D और A
Candidate Answer: D and A
D और A

GovtJobsAlert.In

Download More Papers From www.GovtJobsAlert.In

Download More Papers From www.GovtJobsAlert.In

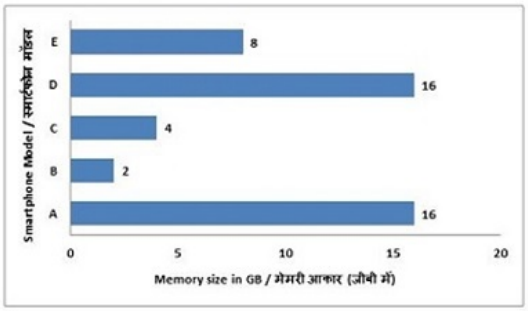

QID : 173 -

The bar graph shows the internal memory size of 5 different smartphone models (A, B, C, D, E). Study the diagram and answer the following questions.

बार ग्राफ 5 भिन्न-भिन्न स्मार्टफोन मॉडलों (A, B, C, D, E) के आंतरिक मेमरी आकार दर्शाता है। इस आरेख का अध्ययन करें और निम्नलिखित प्रश्नों का उत्तर दें।

Even if memory of model C was doubled it would be lesser (in GB) than that of model A by?

भले ही मॉडल C की मेमरी को दोगुना किया जाए, फिर भी यह मॉडल A की तुलना में कितनी कम (जीबी में) होगी?

Options:
1) 8
2) 12

3) 4
4) 16
Correct Answer: 8
Candidate Answer: 8

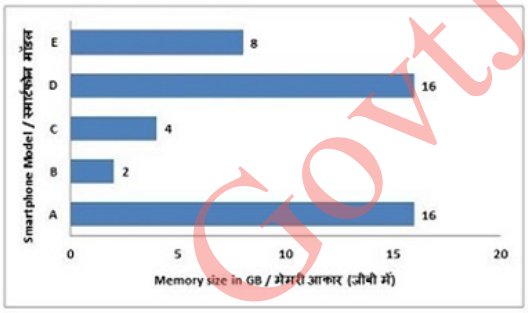

QID : 174 -

The bar graph shows the internal memory size of 5 different smartphone models (A, B, C, D, E). Study the diagram and answer the following questions.

बार ग्राफ 5 भिन्न-भिन्न स्मार्टफोन मॉडलों (A, B, C, D, E) के आंतरिक मेमरी आकार दर्शाता है। इस आरेख का अध्ययन करें और निम्नलिखित प्रश्नों का उत्तर दें।

Even if memory of model D was halved it would be greater (in %) than that of model B by?

भले ही मॉडल D की मेमरी को आधा किया जाए, फिर भी यह मॉडल B की तुलना में कितनी अधिक (% में) होगी?

Options:
1) 300
2) 400

3) 75

4) 50
Correct Answer: 300
Candidate Answer: 300

GovtJobsAlert.In

Download More Papers From www.GovtJobsAlert.In

Download More Papers From www.GovtJobsAlert.In

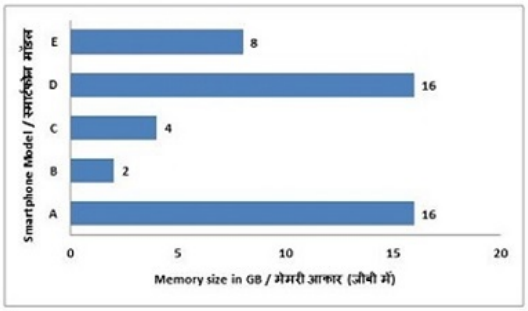

QID : 175 -

The bar graph shows the internal memory size of 5 different smartphone models (A, B, C, D, E). Study the diagram and answer the following questions.

बार ग्राफ 5 भिन्न-भिन्न स्मार्टफोन मॉडलों (A, B, C, D, E) के आंतरिक मेमरी आकार दर्शाता है। इस आरेख का अध्ययन करें और निम्नलिखित प्रश्नों का उत्तर दें।

If price of model E is increased by Rs 12,000 and its memory is doubled the sales remain unchanged. This implies that people are willing to pay Rs _____ per extra GB of memory space.

यदि मॉडल E का मूल्य 12,000 रु बढ़ जाए और इसकी मेमरी को दोगुना कर दिया जाए तो बिक्री में कोई परिवर्तन नहीं होता है। इसका अर्थ है कि लोग प्रति जीबी की अतिरिक्त मेमोरी स्पेस के लिए _____ रु. का भुगतान करने के लिए तैयार हैं।

Options:
1) 1200
2) 1500

3) 1000

4) 800

Correct Answer: 1500

Candidate Answer: 1200

QID : 176 - In the following question, some part of the sentence may have errors. Find out which part of the sentence has an error and select the appropriate option. If a sentence is free from error, select 'No Error'.

My sister had a tough time **(1)**/removing the chewing gum that **(2)**/stuck with her hair.**(3)**/No Error **(4)**

Options:
1) 1
2) 2
3) 3
4) 4

Correct Answer: 3

Candidate Answer: 2

QID : 177 - In the following question, some part of the sentence may have errors. Find out which part of the sentence has an error and select the appropriate option. If a sentence is free from error, select 'No Error'.

The Captain along with **(1)**/his team has been **(2)**/invited to the function.**(3)**/No Error **(4)**

Options:
1) 1
2) 2
3) 3
4) 4

Correct Answer: 4

Candidate Answer: 4

QID : 178 - In the following question, the sentence given with blank to be filled in with an appropriate word. Select the correct alternative out of the four and indicate it by selecting the appropriate option.

Common adverse _____ of this medication include, bleeding, nausea and vomiting.

Options:
1) affects
2) effect
3) effects
4) affect

Correct Answer: effects

Candidate Answer: [NOT ANSWERED]

GovtJobsAlert.In

Download More Papers From www.GovtJobsAlert.In

Download More Papers From www.GovtJobsAlert.In

QID : 179 - In the following question, the sentence given with blank to be filled in with an appropriate word. Select the correct alternative out of the four and indicate it by selecting the appropriate option.

_____ to my political rival's statement, the data reveals crime has not increased in this country.

Options:
1) Accepting
2) Contrary
3) Reference
4) Assisting

Correct Answer: Contrary

Candidate Answer: Accepting

QID : 180 - In the following question, out of the four alternatives, select the word similar in meaning to the word given.

Ravine

Options:
1) Lucid
2) Patent
3) Abyss
4) Palpable

Correct Answer: Abyss

Candidate Answer: Patent

QID : 181 - In the following question, out of the four alternatives, select the word similar in meaning to the word given.

Realm

Options:
1) Vault
2) Azure
3) Lid
4) Dimension

Correct Answer: Dimension

Candidate Answer: Lid

QID : 182 - In the following question, out of the four alternatives, select the word opposite in meaning to the word given.

Rebuff

Options:
1) Rebuke
2) Snub
3) Nix
4) Praise

Correct Answer: Praise

Candidate Answer: Nix

QID : 183 - In the following question, out of the four alternatives, select the word opposite in meaning to the word given.

Recede

Options:
1) Ebb
2) Fade
3) Extend
4) Wane

Correct Answer: Extend

Candidate Answer: Extend

QID : 184 - In the following question, out of the four alternatives, select the alternative which best expresses the meaning of the idiom/phrase.

Ball is in your court

Options:
1) Put the blame on the other person.
2) Request someone to return your belonging.
3) It is up to you to make the next decision or step.
4) To tell someone politely about his/her mistake.

Correct Answer: It is up to you to make the next decision or step.

Candidate Answer: Put the blame on the other person.

QID : 185 - In the following question, out of the four alternatives, select the alternative which best expresses the meaning of the idiom/phrase.

Best of both worlds

Options:
1) Two best teams compete with each other.
2) A situation wherein someone has the privilege of enjoying two different opportunities.
3) Gods who rule heaven and earth.
4) A person who is respected even by his enemies.

GovtJobsAlert.In

Download More Papers From www.GovtJobsAlert.In

Download More Papers From www.GovtJobsAlert.In

Correct Answer: A situation wherein someone has the privilege of enjoying two different opportunities.
Candidate Answer: A situation wherein someone has the privilege of enjoying two different opportunities.

QID : 186 - In the following question, out of the four alternatives, select the alternative which will improve the bracketed part of the sentence. In case no improvement is needed, select "no improvement".

The shoes were very expensive; I couldn't afford **(to buying)** them.
Options:
1) buying
2) to buy
3) bought
4) no improvement
Correct Answer: to buy
Candidate Answer: [NOT ANSWERED]

QID : 187 - In the following question, out of the four alternatives, select the alternative which will improve the bracketed part of the sentence. In case no improvement is needed, select "no improvement".

After they **(had finished)** eating they went for a walk.
Options:
1) no improvement
2) have finished
3) finish
4) will finish
Correct Answer: no improvement
Candidate Answer: [NOT ANSWERED]

QID : 188 - In the following question, out of the four alternatives, select the alternative which is the best substitute of the words/sentence.

Interrupt **(a public speaker)** with derisive or aggressive comments or abuse
Options:
1) Heckle
2) Soothe
3) Allay
4) Dulcify
Correct Answer: Heckle
Candidate Answer: [NOT ANSWERED]

QID : 189 - In the following question, out of the four alternatives, select the alternative which is the best substitute of the words/sentence.

Not being what it purports to be
Options:
1) Legitimate
2) Palpable
3) Evident
4) Spurious
Correct Answer: Spurious
Candidate Answer: [NOT ANSWERED]

QID : 190 - In the following question, four words are given out of which one word is correctly spelt. Select the correctly spelt word.
Options:
1) castegated
2) castigatad
3) castigated
4) casttigated
Correct Answer: castigated
Candidate Answer: castigated

QID : 191 - In the following question, four words are given out of which one word is correctly spelt. Select the correctly spelt word.
Options:
1) poseses
2) posesses
3) possesses
4) posseses
Correct Answer: possesses
Candidate Answer: [NOT ANSWERED]

QID : 192 - The question below consists of a set of labelled sentences. Out of the four options given, select the most logical order of the sentences to form a coherent paragraph.

The room which yielded so

X-the fourth floor of a
Y-boarding-house in Bleecker Street
Z-much satisfaction to the two boys was on

GovtJobsAlert.In

Download More Papers From www.GovtJobsAlert.In

Download More Papers From www.GovtJobsAlert.In

Options:
1) XZY
2) YXZ
3) ZXY
4) ZYX

Correct Answer: ZXY

Candidate Answer: ZXY

QID : 193 - The question below consists of a set of labelled sentences. Out of the four options given, select the most logical order of the sentences to form a coherent paragraph.

By the time government

X-offices or educational institutions
Y-open, many daylight
Z-hours are already lost

Options:
1) YZX
2) ZXY
3) XYZ
4) XZY

Correct Answer: XYZ

Candidate Answer: YZX

QID : 194 - In the following question, a sentence has been given in Active/Passive voice. Out of the four alternatives suggested, select the one which best expresses the same sentence in Passive/Active voice.

Sarla changed the curtains.

Options:
1) Sarla changes the curtains.
2) The curtains were changed by Sarla.
3) The curtain was changed by Sarla.
4) Sarla was the one by whom the curtains were changed.

Correct Answer: The curtains were changed by Sarla.

Candidate Answer: The curtain was changed by Sarla.

QID : 195 - In the following question, a sentence has been given in Direct/Indirect speech. Out of the four alternatives suggested, select the one which best expresses the same sentence in Indirect/Direct speech.

My father said to the stranger, "Where do you live?"

Options:
1) My father asked the stranger where he lives.
2) My father asked the stranger where he has been living.
3) My father asked where he lives to the stranger.
4) My father asked the stranger where he lived.

Correct Answer: My father asked the stranger where he lived.

Candidate Answer: My father asked where he lives to the stranger.

QID : 196 - A passage is given with 5 questions following it. Read the passage carefully and choose the best answer to each question out of the four alternatives.

My coat's pretty warm, even though it cost £9.99 and came from the flea market. It had a label in it, CHRISTIN BIOR, but I cut it out as soon as I got home. You can't work where I work and have CHRISTIN BIOR in your coat. You could have a genuine vintage Christian Dior label. Or something Japanese. Or maybe no label because you make your clothes yourself out of retro fabrics that you source at Alfies Antiques. But not CHRISTIN BIOR.

As I get near Catford Bridge, I start to feel a knot of tension. I really don't want to be late today. My boss has started throwing all sorts of hissy fits about people "swanning in at all times," so I left an extra twenty minutes early, in case it was a bad day. I can already see: It's a god-awful day. They've been having a lot of problems on our line recently and keep cancelling trains with no warning. Trouble is, in London rush hour, you can't just cancel trains. What are all the people who were planning to get on that train supposed to do? Evaporate?

What aspect of the coat she wanted to hide?

Options:
1) That is was too warm.
2) That it was a cheap copy.
3) That it was expensive.
4) That it was from a luxury market.

Correct Answer: That it was a cheap copy.

Candidate Answer: [NOT ANSWERED]

GovtJobsAlert.In

Download More Papers From www.GovtJobsAlert.In

Download More Papers From www.GovtJobsAlert.In

QID : 197 - A passage is given with 5 questions following it. Read the passage carefully and choose the best answer to each question out of the four alternatives.

My coat's pretty warm, even though it cost £9.99 and came from the flea market. It had a label in it, CHRISTIN BIOR, but I cut it out as soon as I got home. You can't work where I work and have CHRISTIN BIOR in your coat. You could have a genuine vintage Christian Dior label. Or something Japanese. Or maybe no label because you make your clothes yourself out of retro fabrics that you source at Alfies Antiques. But not CHRISTIN BIOR.

As I get near Catford Bridge, I start to feel a knot of tension. I really don't want to be late today. My boss has started throwing all sorts of hissy fits about people "swanning in at all times," so I left an extra twenty minutes early, in case it was a bad day. I can already see: It's a god-awful day. They've been having a lot of problems on our line recently and keep cancelling trains with no warning. Trouble is, in London rush hour, you can't just cancel trains. What are all the people who were planning to get on that train supposed to do? Evaporate?

The author would prefer to be seen wearing all of the following types of clothes, except?

Options:
1) Those with the Christian Dior label.
2) Any Japanese brand.
3) Clothes stitched by herself.
4) Those with the CHRISTIN BIOR label.

Correct Answer: Those with the CHRISTIN BIOR label.

Candidate Answer: [NOT ANSWERED]

QID : 198 - A passage is given with 5 questions following it. Read the passage carefully and choose the best answer to each question out of the four alternatives.

My coat's pretty warm, even though it cost £9.99 and came from the flea market. It had a label in it, CHRISTIN BIOR, but I cut it out as soon as I got home. You can't work where I work and have CHRISTIN BIOR in your coat. You could have a genuine vintage Christian Dior label. Or something Japanese. Or maybe no label because you make your clothes yourself out of retro fabrics that you source at Alfies Antiques. But not CHRISTIN BIOR.

As I get near Catford Bridge, I start to feel a knot of tension. I really don't want to be late today. My boss has started throwing all sorts of hissy fits about people "swanning in at all times," so I left an extra twenty minutes early, in case it was a bad day. I can already see: It's a god-awful day. They've been having a lot of problems on our line recently and keep cancelling trains with no warning. Trouble is, in London rush hour, you can't just cancel trains. What are all the people who were planning to get on that train supposed to do? Evaporate?

Why is her boss angry?

Options:
1) Because he has started suffering from fits.
2) Because it is a bad day.
3) Because she was late the day before.
4) Because employees are coming late to work.

Correct Answer: Because employees are coming late to work.

Candidate Answer: [NOT ANSWERED]

QID : 199 - A passage is given with 5 questions following it. Read the passage carefully and choose the best answer to each question out of the four alternatives.

My coat's pretty warm, even though it cost £9.99 and came from the flea market. It had a label in it, CHRISTIN BIOR, but I cut it out as soon as I got home. You can't work where I work and have CHRISTIN BIOR in your coat. You could have a genuine vintage Christian Dior label. Or something Japanese. Or maybe no label because you make your clothes yourself out of retro fabrics that you source at Alfies Antiques. But not CHRISTIN BIOR.

As I get near Catford Bridge, I start to feel a knot of tension. I really don't want to be late today. My boss has started throwing all sorts of hissy fits about people "swanning in at all times," so I left an extra twenty minutes early, in case it was a bad day. I can already see: It's a god-awful day. They've been having a lot of problems on our line recently and keep cancelling trains with no warning. Trouble is, in London rush hour, you can't just cancel trains. What are all the people who were planning to get on that train supposed to do? Evaporate?

What has been the problem with London trains lately?

Options:
1) The trains have become awful.
2) There are more trains during rush hour.
3) People are late to work because of train delays.
4) Trains are cancelled without prior intimation.

Correct Answer: Trains are cancelled without prior intimation.

Candidate Answer: [NOT ANSWERED]

QID : 200 - A passage is given with 5 questions following it. Read the passage carefully and choose the best answer to each question out of the four alternatives.

My coat's pretty warm, even though it cost £9.99 and came from the flea market. It had a label in it, CHRISTIN BIOR, but I cut it out as soon as I got home. You can't work where I work and have CHRISTIN BIOR in your coat. You could have a genuine vintage Christian Dior label. Or something Japanese. Or maybe no label because you make your clothes yourself out of retro fabrics that you source at Alfies Antiques. But not CHRISTIN BIOR.

As I get near Catford Bridge, I start to feel a knot of tension. I really don't want to be late today. My boss has started throwing all sorts of hissy fits about people "swanning in at all times," so I left an extra twenty minutes early, in case it was a bad day. I can already see: It's a god-awful day. They've been having a lot of problems on our line recently and keep cancelling trains with no warning. Trouble is, in London rush hour, you can't just cancel trains. What are all the people who were planning to get on that train supposed to do? Evaporate?

Which of the following situations creates a 'bad day' for the author?

Download More Papers From www.GovtJobsAlert.In

Download More Papers From www.GovtJobsAlert.In

Options:
1) Being caught wearing a cheap brand coat.
2) Cancelled trains during London rush hour.
3) When other employees are on time but she is late.
4) Having to spend money on expensive clothes.

Correct Answer: Cancelled trains during London rush hour.

Candidate Answer: [NOT ANSWERED]

GovtJobsAlert.In

Download More Papers From www.GovtJobsAlert.In